UNIT – 1
RELATIONS AND FUNCTIONS
TWO MARKS

Ex 1.1 If A = {1,3,5} and B = {2,3}, then (i) find AxB and BxA. (ii) Is AxB = BxA? If not why? (iii) Show that n(AxB) = n(BxA) = n(A) × n(B).

Ex 1.2 If A x B = {(3,2), (3,4), (5,2), (5,4)}, then find A and B.

EXERCISE 1.1

1. Find A x B, A x A and B x A (i) A = {2,−2,3} and B = {1,−4} (ii) A = B = {p, q} (iii) A = {m, n}; B = ∅.

2. Let A = {1,2,3} and B = { x/ x is a prime number less than 10}. Find A x B and B x A.

3. If B×A = {(−2,3), (−2,4), (0,3), (0,4), (3,3), (3,4)} find A and B.

7. Let A = The set of all natural numbers less than 8, B=The set of all prime numbers less than 8, C = The set of even prime number. Verify that
(i) (A∩B)Xc = (AxC)∩(BxC) **(ii)** Ax(B−C) = (AxB) − (AxC)

EXERCISE 1.2

2. Let A={1,2,3,4,…,45} and R be the relation defined as "is a square of" on A. Write R as a subset of A×A. Also, find the domain and range of R.

3. A Relation R is given by the set $\{(x, y) \mid y = x+3, x \in \{0,1,2,3,4,5\}\}$. Find its domain and range.

Ex 1.6 Let X = {1,2,3,4} and Y = {2,4,6,8,10} and R = {(1,2), (2,4),(3,6),(4,8)}. Show that R is a function and find its domain, co-domain and range?

Ex 1.7 A relation f is defined by $f(x) = x^2 - 2$ where, $x \in \{-2, -1, 0, 1, 3\}$ (i) List the elements of f (ii) Is f a function?

EXERCISE 1.3

1. Let $f = \{(x, y)/x, y \in N \text{ and } y = 2x\}$ be a relation on N. Find the domain, co-domain and range. Is this relation a function?

2. Let $X = \{3, 4, 6, 8\}$. Determine whether the relation R = $\{(x, f(x))/ x \in X, f(x) = x^2+1\}$ is a function from X to N?

5. Let $f(x) = 2x + 5$. If $x \neq 0$ then find $\dfrac{f(x+2)-f(2)}{x}$.

8. A function f is defined by $f(x) = 3 - 2x$. Find x such that $f(x^2) = (f(x))^2$.

9. A plane is flying at a speed of 500 km per hour. Express the distance d travelled by the plane as function of time t in hours.

Ex 1.10

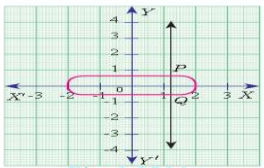

Fig. 1.18(a)

Using vertical line test, determine which of the following curves represent a function?

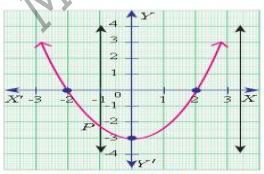
Fig. 1.18(b)

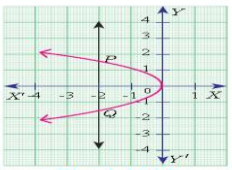
Fig. 1.18(c)

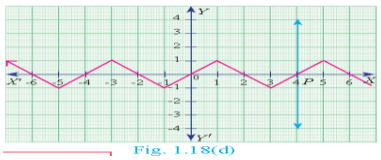
Fig. 1.18(d)

Ex 1.12

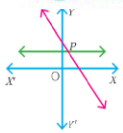

Fig. 1.35(a)

Using horizontal line test for the following figures, determine which of the following functions are one-one.

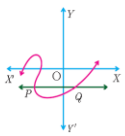
Fig. 1.35(b)

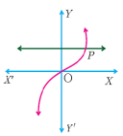
Fig. 1.35(c)

Ex 1.13 Let $A = \{1,2,3\}$, $B = \{4,5,6,7\}$ and $f = \{(1,4), (2,5), (3,6)\}$ be a function from A to B. Show that f is one-one but not onto function.

Ex 1.14 If $A = \{-2, -1, 0, 1, 2\}$ and $f: A \to B$ is an onto function defined by $f(x) = x^2 + x + 1$ then find B.

Ex 1.17 Let f be a function from R to R defined by $f(x) = 3x - 5$. Find the values of a and b given that $(a, 4)$ and $(1, b)$ belong to f.

MKS TAMIL FRIENDS

Subscribe more Us YouTube/ MKS TAMIL FRIENDS

EXERCISE 1.4

1.

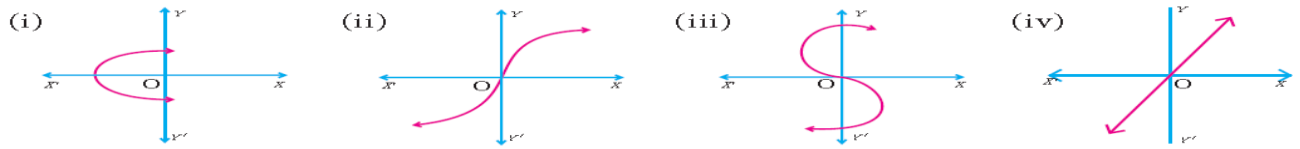

Determine whether the graph given below represent functions. Give reason for your answers concerning each graph.

3. Represent the function $f = \{(1,2), (2,2), (3,2), (4,3), (5,4)\}$ through (i) an arrow diagram (ii) a table (iii) a graph.

4. Show that the function $f: N \to N$ defined by $(x) = 2x - 1$ is one-one but not onto.

5. Show that the function $f: N \to N$ defined by $(m) = m^2 + m + 3$ is one-one function.

6. Let $A = \{1, 2, 3, 4\}$ *and* $B = N$. Let $f: A \to B$ be defined by $(x) = x^3$ then, (i) find the range of f (ii) identify the type of function.

7. In each of the following cases state whether the function is bijective or not. Justify your answer.
(i) $f: R \to R$ defined by $f(x) = 2x + 1$ (ii) $f: R \to R$ defined by $f(x) = 3 - 4x^2$

8. Let $A = \{-1,1\}, B = \{0,2\}$. If the function $f: A \to B$ defined by $(x) = ax + b$ is an onto function? Find a and b.

11. The distance S an object travels under the influence of gravity in time t seconds is given by $S(t) = \frac{1}{2}gt^2 + at + b$ where, (g is the acceleration due to gravity), a, b are constants. Check if the function $S(t)$ is one-one.

Ex 1.20 Find $f \circ g$ and $g \circ f$ when $f(x) = 2x + 1$ and $g(x) = x^2 - 2$.

Ex 1.21 Represent the function $f(x) = \sqrt{2x^2 - 5x + 3}$ as a composition of two functions.

Ex 1.22 If $f(x) = 3x - 2, g(x) = 2x + k$ and if $f \circ g = g \circ f$, then find the value of k.

Ex 1.23 Find k if $fof(k) = 5$, where $f(k) = 2k - 1$.

EXERCISE 1.5

1. Using the functions f and g given below, find fog and gof. Check whether $fog = gof$.
(i) $f(x) = x - 6, g(x) = x^2$ (ii) $f(x) = \frac{2}{x}, g(x) = 2x^2 - 1$ (iii) $f(x) = \frac{x+6}{3}, g(x) = 3 - x$
(iv) $f(x) = 3+x, g(x) = x - 4$ (v) $f(x) = 4x^2 - 1, g(x) = 1+x$

2. Find the value of k, such that $fog = gof$ for the following:
(i) $f(x) = 3x + 2, g(x) = 6x - k$ (ii) $f(x) = 2x - k, g(x) = 4x + 5$.

3. If $f(x) = 2x - 1, g(x) = \frac{x+1}{2}$, show that $fog = gof = x$.

4. (i) If $f(x) = x^2 - 1$, $g(x) = x - 2$ find a, if $g \circ f(a) = 1$. (ii)Find k, if $f(k) = 2k - 1$ and $f \circ f(k) = 5$.

6. Let $f(x) = x^2 - 1$. Find $(i) fof$ $(ii) fofof$

9. Let $f = \{(-1, 3), (0, -1), (2, -9)\}$ be a linear function from Z into Z. Find $f(x)$.

10. In electrical circuit theory, a circuit $C(t)$ is called a linear circuit if it satisfies the superposition principle given by $C(at_1 + bt_2) = aC(t_1) + bC(t_2)$, where a, b are constants. Show that the circuit $C(t) = 3t$ is linear.

UNIT EXERCISE – 1

1. If the ordered pairs $(x^2 - 3x, y^2 + 4y)$ and $(-2,5)$ are equal, then find x and y.

2. The Cartesian product AxA has 9 elements among which $(-1,0)$ and $(0,1)$ are found. Find the set A and the remaining elements of AxA.

4. Let A = {9,10,11,12,13,14,15,16,17} and let f: A →N be defined by $f(n)$ = the highest prime factor of n ∈ A. Write f as a set of ordered pairs and find the range of f.

MKS TAMIL FRIENDS

Subscribe more Us YouTube/ MKS TAMIL FRIENDS

5. Find the domain of the function $f(x) = \sqrt{1+\sqrt{1-\sqrt{1-x^2}}}$

7. Let A ={1,2}, B = {1,2,3,4}, C = {5,6} and D = {5,6,7,8}. Verify whether AxC is a subset of BxD?

8. If $f(x) = \frac{x-1}{x+1}$, $x \neq 1$ show that $f(f(x)) = \frac{-1}{x}$, provided $x \neq 0$.

FIVE MARKS

Ex 1.3 Let A={ $x \in$ N / 1 < x < 4}, B ={ $x \in$W | $0 \leq x < 2$} and C={ $x \in$ N | $x < 3$}. Then verify that
(i) A x (B U C) = (A x B) U (A x C) (ii) A x (B ∩ C) = (A x B) ∩ (A x C).

EXERCISE 1.1

4. If A={5,6}, B={4,5,6}, C={5,6,7}, Show that AxA=(BxB)∩(CxC).

5. Given A={1,2,3},B={2,3,5},C={3,4}and D={1,3,5},check if (A∩C)x(B∩D)=(AxB)∩(CxD) is true?

6. Let A = {$x \in$ W / $x < 2$},B = { $x \in$ N / 1 < x ≤ 4 } and C = { 3, 5}. Verify that
(i) Ax(BUC) = (AxB)U(AxC) **(ii)** Ax(B∩C) = (AxB)∩(AxC) **(iii)** (AUB)xC=(AxC)U(BxC)

EX 1.4 Let A = {3,4,7,8} and B={1,7,10}. Which of the following sets are relations from A to B?
(i) R_1 = {(3,7), (4,7), (7,10), (8,1)} (ii) R_2={(3,1), (4,12)}
(iii) R_3 = {(3,7), (4,10), (7,7), (7,8), (8,11), (8,7), (8,10)}

Ex 1.5

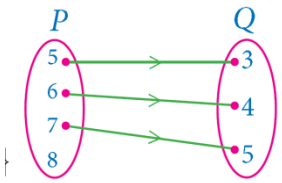

The arrow diagram shows a relationship between the sets P and Q. Write the relation in (i) Set builder form (ii) Roster form (iii) What is the domain and range of R.

EXERCISE 1.2

1. Let A={1,2,3,7} and B={3,0, − 1,7}, which of the following are relation from A to B?
(i) R_1={(2,1), (7,1)} (ii) R_2={(−1,1)} (iii) R_3={(2,−1), (7,7), (1,3)}
(iv) R_4={(7,−1), (0,3), (3,3), (0,7)}

4. Represent each of the given relations by (a) an arrow diagram, (b) a graph and (c) a set in roster form, wherever possible.
(i) {(x, y) / x=2y, x∈{2,3,4,5},y∈{1,2,3,4} **(ii)** {(x, y) / y = x+3, x, y are natural numbers < 10}

5. A company has four categories of employees given by Assistants(A), Clerks(C), Managers (M) and an Executive Officer(E). The company provide Rs.10,000, Rs.25,000, Rs.50,000 and Rs.1,00,000 as salaries to the people who work in the categories A, C, M and E respectively. If A_1, A_2, A_3, A_4 and A_5 were Assistants; C_1, C_2, C_3, C_4 were Clerks; M_1, M_2, M_3 were Managers and E_1, E_2 were Executive Officers and if the relation R is defined by xRy, where x is the salary given to person y, express the relation R through an ordered pair and an arrow diagram.

Ex 1.8 If X={−5, 1, 3,4} and Y={a, b, c}, then which of the following relations are functions from X to Y. **(i)** R_1={(−5,a), (1,a), (3,b)} **(ii)** R_2={(−5,b), (1,b), (3,a), (4,c)}
(iii) R_3={(− 5,a), (1,a), (3,b), (4,c), (1,b)}

Ex 1.9 Given $f(x) = 2x - x^2$, find (i) $f(1)$ (ii) $f(x+1)$ (iii) $f(x) + f(1)$.

EXERCISE 1.3

3. Given the function $f: x \to x^2 - 5x + 6$, evaluate (i) f(-1) (ii) f(2a) (iii)f(2) (iv) f(x-1)

4.

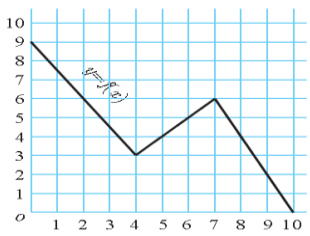

A graph representing the function $f(x)$ is given in the figure, it is clear that $f(9) = 2$. (i) Find the following values of the function (a) $f(0)$ (b) $f(7)$ (c) $f(2)$ (d) $f(10)$ (ii) For what value of x is $f(x) = 1$? (iii) Describe the following (a) Domain (b) Range. (iv) What is the image of 6 under f?

6. A function f is defined by $f(x) = 2x - 3$. **(i)** Find $\frac{f(0)+f(1)}{2}$.
(ii) Find x such that $f(x) = 0$. **(iii)** Find x such that $f(x) = x$.
(iv) Find x such that $f(x) = f(1-x)$.

7.

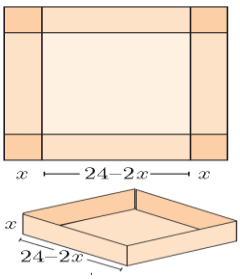

An open box is to be made from a square piece of material, 24 cm on a side, by cutting equal squares from the corners and turning up the sides as shown in the figure. Express the volume V of the box as a function of x.

MKS TAMIL FRIENDS

Subscribe more Us YouTube/ MKS TAMIL FRIENDS

10. The data in the adjacent table depicts the length of a woman's forehand and her corresponding height. Based on this data, a student finds a relationship between the height (y) and the forehand length(x) as $y = ax + b$, where a, b are constants. **(i)** Check if this relation is a function. **(ii)** Find a *and* b. **(iii)** Find the height of a woman whose forehand length is 40 cm. **(iv)** Find the length of forehand of a woman if her height is 53.3 inches.

Length 'x' of forehand (in cm)	Height 'y' (in inches)
45.5	65.5
35	56
45	65
50	69.5
55	74

Ex 1.11 Let $A = \{1,2,3,4\}$ *and* $B = \{2,5,8,11,14\}$ be two sets. Let $f: A \to B$ be a function given by $f(x) = 3x - 1$. Represent this function (i) by arrow diagram (ii) in a table form (iii) as a set of ordered pairs (iv) in a graphical form.

Ex 1.15 Let f be a function $f: N \to N$ be defined by $f(x) = 3x + 2, x \in N$ (i) Find the images of 1,2,3 (ii) Find the pre-images of 29, 53 (iii) Identify the type of function.

Ex 1.16 Forensic scientists can determine the height (in cm) of a person based on the length of their thigh bone. They usually do so using the function $h(b) = 2.47b + 54.10$ where b is the length of the thigh bone. **(i)** Check if the function h is one-one. **(ii)** Also find the height of a person if the length of his thigh bone is 50 cm. **(iii)** Find the length of the thigh bone if the height of a person is 147.96 cm.

Ex 1.18 The distance S (in km) travelled by a particle in time t hours is given by $S(t) = \frac{t^2+t}{2}$. Find the distance travelled by the particle after (i) three and half hrs. (ii) eight hrs and fifteen min.

Ex 1.19 If the function $f: R \to R$ is defined by $f(x) = \begin{cases} 2x + 7 & \text{if } x < -2 \\ x^2 - 2 & \text{if } -2 \le x < 3 \\ 3x - 2 & \text{if } x \ge 3 \end{cases}$

then the values of (i) $f(4)$ (ii) $f(-2)$ (iii) $f(4) + 2f(1)$ (iv) $\frac{f(1)-3f(4)}{f(-3)}$

EXERCISE 1.4

2. Let $f: A \to B$ be a function defined by $f(x) = \frac{x}{2} - 1$, where $A = \{2,4,6,10,12\}$, $B = \{0,1,2,4,5,9\}$. Represent f by (i) set of ordered pairs (ii) a table (iii) an arrow diagram (iv) a graph.

9. If the function f is defined by $f(x) = \begin{cases} x + 2 & \text{if } x > 1 \\ 2 & \text{if } -1 \le x \le 1 \\ x - 1 & \text{if } -3 < x < -1 \end{cases}$

find the values of $(i)\ f(3)$ $(ii)\ f(0)$ $(iii)\ f(-1.5)$ $(iv)\ f(2) + f(-2)$.

10. A function $f: [-5,9] \to R$ is defined as follows: $f(x) = \begin{cases} 6x + 1 & \text{if } -5 \le x < 2 \\ 5x^2 - 1 & \text{if } 2 \le x < 6 \\ 3x - 4 & \text{if } 6 \le x \le 9 \end{cases}$

Find (i) $f(-3) + f(2)$ (ii) $f(7) - f(1)$ (iii) $2f(4) + f(8)$ $(iv)\ \frac{2f(-2)-f(6)}{f(4)+f(-2)}$.

12. The function 't' which maps temperature in Celsius (C) into temperature in Fahrenheit (F) is defined by $t(C) = F$ where $F = \frac{9}{5}C + 32$. Find (i) t(0) (ii) t(28) (iii) t(−10) (iv) the value of C when $t(C) = 212$ (v) the temperature when the Celsius value is equal to the Fahrenheit value.

Ex 1.24 If $f(x) = 2x + 3, g(x) = 1 - 2x$ and $h(x) = 3x$. Prove that $f\ o\ (g\ o\ h) = (f\ o\ g)\ o\ h$.

Ex 1.25 Find x if $gff(x) = fgg(x)$, given $f(x) = 3x + 1$ and $g(x) = x + 3$.

EXERCISE 1.5

5. Let $A, B, C \subseteq N$ and a function $f: A \to B$ be defined by $f(x) = 2x + 1$ and $g: B \to C$ be defined by $g(x) = x^2$. Find the range of fog and gof.

7. If $f: R \to R$ and $g: R \to R$ are defined by $f(x) = x^5$ and $g(x) = x^4$ then check if f, g are one-one and fog is one-one?

MKS TAMIL FRIENDS

Subscribe more Us YouTube/ MKS TAMIL FRIENDS

8. Consider the functions $f(x)$, $g(x)$, $h(x)$ are given below. Show that $(fog)oh = fo(goh)$ in each case. (i) $f(x) = x - 1$, $g(x) = 3x + 1$ and $h(x) = x^2$

(ii) $f(x) = x^2$, $g(x) = 2x$ and $h(x) = x + 4$. (iii) $f(x) = x - 4$, $g(x) = x^2$ and $h(x) = 3x - 5$.

UNIT EXERCISE – 1

3. Given that $f(x) = \begin{cases} \sqrt{x-1}; & x \geq 1 \\ 4; & x < 1 \end{cases}$

Find (i) $f(0)$ (ii) $f(3)$ (iii) $f(a+1)$ in terms of a. (given that $a \geq 0$).

6. If $f(x) = x^2$, $g(x) = 3x$ and $h(x) = x - 2$, Prove that $(f\ o\ g)\ o\ h = f\ o\ (g\ o\ h)$.

9. The functions f and g are defined by $f(x) = 6x + 8$; $g(x) = \frac{x-2}{3}$

(i) Calculate the value of $gg(\frac{1}{2})$ (ii) Write an expression for $gf(x)$ in its simplest form.

10. Write the domain of the following real functions (i) $f(x) = \frac{2x+1}{x-9}$ (ii) $p(x) = \frac{-5}{4x^2+1}$

(iii) $g(x) = \sqrt{x-2}$ (iv) $h(x) = x+6$.

****

UNIT : 2 - NUMBERS AND SEQUENCES

TWO MARKS

Ex 2.1 We have 34 cakes. Each box can hold 5 cakes only. How many boxes we need to pack and how many cakes are unpacked?

Ex 2.2 Find the quotient and remainder when a is divided by b in the following cases
$(i)\ a = -12, b = 5\ (ii)\ a = 17, b = -3\ (iii)\ a = -19, b = -4$

Ex 2.3 Show that the square of an odd integer is of the form $4q + 1$, for some integer q.

Ex 2.4 If the Highest Common Factor of 210 and 55 is expressible in the form $55x - 325$, find x.

Ex 2.5 Find the greatest number that will divide 445 and 572 leaving remainders 4 and 5 respectively.

EXERCISE 2.1

1. Find all the positive integers, when divided by 3 leaves remainder 2.

2. A man has 532 flower pots. He wants to arrange them in rows such that each row contains 21 flower pots. Find the number of completed rows and how many flower pots are left over.

4. When the positive integers a, b and c are divided by 13, the respective remainders are 9, 7 and 10. Show that $a + b + c$ is divisible by 13.

5. Prove that square of any integer leaves the remainder either 0 or 1 when divided by 4.

9. A positive integer when divided by 88 gives the remainder 61. What will be the remainder when the same number is divided by 11?

10. Prove that two consecutive positive integers are always coprime.

Ex 2.7

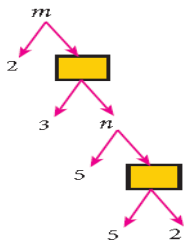

In the given factor tree, find the numbers m and n.

Ex 2.8 Can the number 6, n being a natural number end with the digit 5? Give reason for your answer.

Ex 2.9 Is $7 \times 5 \times 3 \times 2 + 3$ a composite number? Justify your answer.

EXERCISE 2.2

1. For what values of natural number n, 4^n can end with the digit 6?

2. If m, n are natural numbers, for what values of m, does $2^n \times 5^m$ ends in 5?

6. Find the LCM and HCF of 408 and 170 by applying the fundamental theorem of arithmetic.

Ex 2.12 Determine the value of d such that $15 \equiv 3\ (mod\ d)$.

Ex 2.13 Find the least positive value of x such that $(i)\ 67+x \equiv 1(mod\ 4)\ (ii)\ 98 \equiv (x+4)(mod\ 5)$.

Ex 2.14 $Solve\ 8x \equiv 1\ (mod\ 11)$.

Ex 2.15 Compute x, such that $10^4 \equiv x\ (mod\ 19)$.

MKS TAMIL FRIENDS

Subscribe more Us YouTube/ MKS TAMIL FRIENDS

Ex 2.16 Find the number of integer solutions of $3x \equiv 1\ (mod\ 15)$.

Ex 2.17 A man starts his journey from Chennai to Delhi by train. He starts at 22.30 hours on Wednesday. If it takes 32 hours of travelling time and assuming that the train is not late, when will he reach Delhi?

Ex 2.18 Kala and Vani are friends. Kala says, " Today is my birthday" and she asks Vani, "When will you celebrate your birthday?" Vani replies," Today is Monday and I celebrated my birthday 75 days ago". Find the day when Vani celebrated her birthday.

EXERCISE 2.3

1. Find the least positive value of x such that (i) $71 \equiv x$ (mod 8) (ii) $78 + x \equiv 3$(mod 5)
(iii) $89 \equiv (x + 3)$ (mod 4) (iv) $96 \equiv \frac{x}{7}$ (mod 5) (v) $5x \equiv 4$(mod 6)

2. If x *is congruent to* 13 *modulo* 17 then $7x - 3$ is congruent to which number *modulo* 17?

3. Solve $5x \equiv 4\ (mod\ 6)$.

4. Solve $3x - 2 \equiv 0\ (mod\ 11)$.

5. What is the time 100 hours after 7 a.m.?

6. What is the time 15 hours before 11 p.m.?

7. Today is Tuesday. My uncle will come after 45 days. In which day my uncle will be coming?

Ex 2.19 Find the next 3 terms of the sequences$(i)\ \frac{1}{2}, \frac{1}{6}, \frac{1}{14}, \ldots\ (ii)\ 5, 2, -1, -4, \ldots (iii) 1, 0.1, 0.001, \ldots$

Ex 2.20 Find the general term for the following sequences $(i) 3, 6, 9, \ldots\ (ii)\ \frac{1}{2}, \frac{2}{3}, \frac{3}{4}, \ldots\ (iii)\ 5, -25, 125, \ldots$

Ex 2.21 The general term of a sequence is defined as $a_n = \begin{cases} n(n+3)\ ;\ n \in \text{N is odd} \\ n^2 + 1\ \ ;\ n \in \text{N is even} \end{cases}$

Find the eleventh and eighteenth terms.

Ex 2.22 Find the first five terms of the following sequence. $a_1 = 1, a_2 = 1, a_n = \frac{a_{n-1}}{a_{n-2} + 3}\ ; n \geq 3, n \in N$

EXERCISE 2.4

1. Find the next 3 terms of the following sequence. (i) 8, 24, 72,… (ii) 5,1, − 3, …(iii) $\frac{1}{4}, \frac{2}{9}, \frac{3}{16}, \ldots$

2. Find the first four terms of the sequences whose n_{th} terms are given by
(i) $a_n = n^3 - 2$ (ii) $a_n = (-1)^{n+1}\ n(n+1)$ (iii) $a_n = 2n^2 - 6$.

3. Find the nth term of the following sequences (i) 2,5,10,17,… (ii) $0, \frac{1}{2}, \frac{2}{3}, \ldots$ (iii) 3,8,13,18, …

4. Find the indicated terms of the sequences whose n^{th} terms are given by
(i) $a_n = \frac{5n}{n+2}$; a_6 and a_{13} (ii) $a_n = -(n^2 - 4)$; a_4 and a_{11}.

5. Find a_8 and a_{15} whose n^{th} term is $a_n = \begin{cases} \frac{n^2-1}{n+3}\ ;\ n\ is\ even, n \in N \\ \frac{n^2}{2n+1}\ ;\ n\ is\ odd\ ,\ n \in N \end{cases}$

6. If $a_1 = 1$, $a_2 = 1$ and $a_n = 2a_{n-1} + a_{n-2}$, $n \geq 3$, $n \in N$, then find the first six terms of the sequence.

Ex 2.23 Check whether the following sequence are in A.P. or not?
(i) $x+2, 2x + 3, 3x+4, \ldots$ (ii) 2,4,8,16,…. (iii) $3\sqrt{2}, 5\sqrt{2}, 7\sqrt{2}, 9\sqrt{2}, \ldots$

Ex 2.24 Write an A.P. whose first term is 20 and common difference is 8.

Ex 2.25 Find the 15th, 24th and n^{th} term (general term) of an A.P. given by 3,15,27,39,…

Ex 2.26 Find the number of terms in the A.P. 3,6,9,12,…,111.

EXERCISE 2.5

1. Check whether the following sequences are in A.P. (i) $a - 3$, $a - 5$, $a - 7$,… (ii) $\frac{1}{2}, \frac{1}{3}, \frac{1}{4}, \frac{1}{5}, \ldots$
(iii) 9,13,17,21,25,… (iv) $\frac{-1}{3}, 0, \frac{1}{3}, \frac{2}{3} \ldots$(iv) $1, -1, 1, -1, 1, -1, \ldots$

2. First term a and common difference d are given below. Find the corresponding A.P.
(i) $a = 5, d = 6$ (ii) $a = 7, d = -5$ (iii) $a = \frac{3}{4}, d = \frac{1}{2}$

MKS TAMIL FRIENDS

Subscribe more Us YouTube/ MKS TAMIL FRIENDS

3. Find the first term and common difference of the Arithmetic Progressions whose nth terms are given below. (i) $t_n = -3 + 2n$, (ii) $t_n = 4 - 7n$

4. Find the 19th term of an A.P. $-11, -15, -19, \ldots$

5. Which term of an A.P. 16, 11, 6, 1, … is -54?

6. Find the middle term(s) of an A.P. 9, 15, 21, 27, … , 183.

7. If nine terms ninth term is equal to the fifteen times fifteenth term, show that six times twenty fourth term is zero.

8. If $3 + k, 18 - k, 5k + 1$ are in A.P. then find k.

9. Find x, y and z, given that the numbers x, 10, y, 24, z are in A.P.

10. In a theatre, there are 20 seats in the front row and 30 rows were allotted. Each successive row contains two additional seats than its front row. How many seats are there in the last row?

Ex 2.31 Find the sum of first 15 terms of the A.P. 8, $7\frac{1}{4}, 6\frac{1}{2}, 5\frac{3}{4}, \ldots$

Ex 2.35 In an A.P. the sum of first n terms is $\frac{5n^2}{2} + \frac{3n}{2}$. Find the 17th term.

Ex 2.38 The houses of a street are numbered from 1to 49. Senthil's house is numbered such that the sum of numbers of the houses prior to Senthil's house is equal to the sum of numbers of the houses following Senthil's house. Find Senthil's house number?

EXERCISE 2.6

1. Find the sum of the following (i) 3, 7, 11,… up to 40 terms (ii) 102, 97, 92,… upto 27 terms. (iii) 6+13+20+…+97.

2. How many consecutive odd integers beginning with 5 will sum to 480?

3. Find the sum of first 28 terms of an A.P. whose nth term is $4n - 3$.

9. A man repays a loan of Rs.65,000 by paying Rs.400 in the first month and then increasing the payment by Rs.300 every month. How long will it take for him to clear the loan?

Ex 2.40 Which of the following sequences form a G.P.? (i) 7, 14, 21, 28,… (ii) $\frac{1}{2}$, 1, 2, 4,… (iii) 5, 25, 50, 75,…

Ex 2.41 Find the G.P. whose first term and common ratios are given by (i) $a = -7$, $r = 6$ (ii) $a = 256$, $r = 0.5$.

Ex 2.42 Find the 8th term of the G.P. 9, 3, 1,…

EXERCISE 2.7

1. Which of the following sequences are in G.P.?

(i) 3, 9, 27, 81,… (ii) 4, 44, 444, 4444,… (iii) 0.5, 0.05, 0.005,… (iv) $\frac{1}{3}, \frac{1}{6}, \frac{1}{12}, \ldots$

(v) $1, -5, 25, -125, \ldots$ (vi) 120, 60, 30, 18,… (vii) 16, 4, 1, $\frac{1}{4}, \ldots$

2. Write the first three terms of the G.P. whose first term and the common ratio are given below.

(i) $a = 6$, r = 3 (ii) $a = \sqrt{2}$, r = $\sqrt{2}$ (iii) $a = 1000$, r = $\frac{2}{3}$.

3. In a G.P. 729, 243, 81,… find t_7.

4. Find x so that $x + 6$, $x + 12$ and $x + 15$ are consecutive terms of a G.P.

5. Find the number of terms in the following G.P. (i) 4, 8, 16,…, 8192? (ii) $\frac{1}{3}, \frac{1}{9}, \frac{1}{27}, \ldots, \frac{1}{2187}$.

8. If a, b, c are in A.P. then show that $3^a, 3^b, 3^c$, are in G.P.

Ex 2.46 Find the sum of 8 terms of the G.P. $1, -3, 9, -27, \ldots$

Ex 2.47 Find the first term of a G.P. in which $S_6 = 4095$ and r = 4.

Ex 2.48 How many terms of the series 1 + 4 + 1 6 + … make the sum 1365?

Ex 2.49 Find the sum $3 + 1 + \frac{1}{3} + \ldots \infty$.

Ex 2.50 Find the rational form of the number 0.6666…

MKS TAMIL FRIENDS

Subscribe more Us YouTube/ MKS TAMIL FRIENDS

EXERCISE 2.8

1. Find the sum of first n terms of the G.P. (i) 5, $-3, \frac{9}{5}, \frac{-27}{25}, \ldots$ (ii) 256, 64, 16,…

2. Find the sum of first six terms of the G.P.5, 15, 45,…

3. Find the first term of the G.P. whose common ratio 5 and whose sum to first 6 terms is 46872.

4. Find the sum to infinity of (i) 9 + 3 + 1 +… (ii) $21 + 14 + \frac{28}{3} + \ldots$

5. If the first term of an infinite G.P. is 8 and its sum to infinity is $\frac{32}{3}$ then find the common ratio.

9. Find the rational form of the number $0.\overline{123}$.

Ex 2.54 Find the value of (i) 1 + 2 + 3 + … + 50 (ii) 16 + 17 + 18 + … + 75.

Ex 2.55 Find the sum of (i)1 + 3 + 5 +…+ to 40 terms. (ii)2 + 4 + 6 + … + 80 (iii)1 + 3 + 5 + … + 55.

Ex 2.56 Find the sum of (i) $1^2 + 2^2 + \ldots + 19^2$ (ii) $5^2 + 10^2 + 15^2 + \ldots + 105^2$ (iii) $15^2 + 16^2 + 17^2 + \ldots + 28^2$

Ex 2.57 Find the sum of (i) $1^3 + 2^3 + 3^3 + \ldots + 16^3$ (ii) $9^3 + 10^3 + \ldots + 21^3$.

Ex 2.58 If $1 + 2 + 3 + \ldots + n = 666$ then find n.

EXERCISE 2.9

1. Find the sum of the following series

(i) 1 + 2 + 3 +…+ 60 (ii) 3 + 6 + 9 +…+ 96 (iii) 51 + 52 + 53 +…+ 92 (iv) 1 + 4 + 9 + 16 +…+ 225

(v) $6^2 + 7^2 + 8^2 + \ldots + 21^2$ (vi) $10^3 + 11^3 + 12^3 + \ldots + 20^3$ (vii) 1 + 3 + 5 +…+ 71

2. If $1 + 2 + 3 + \ldots + k = 325$, then find $1^3 + 2^3 + 3^3 + \ldots k^3$.

3. If $1^3 + 2^3 + 3^3 + \ldots + k^3 = 44100$, then find 1+2+3+…+$k$.

UNIT EXRECISE - 2

1. Prove that $n^2 - n$ divisible by 2 for every positive integer n.

4. Show that 107 is of the form $4q + 3$ for any integer q.

6. Find the 12th term from the last term of the A.P. – 2, – 4 , – 6 ,…, –100.

FIVE MARKS

Ex 2.6 Find the HCF of 396, 504, 636.

EXERCISE 2.1

3. Prove that the product of two consecutive positive integers is divisible by 2.

6. Use Euclid's Division Algorithm to find the Highest Common Factor (HCF) of (i) 340 and 412 (ii) 867 and 255 (iii) 10224 and 9648 (iv) 84,90 and 120.

7. Find the largest number which divides 1230 and 1926 leaving remainder 12 in each case.

8. If d is the Highest Common Factor of 32 and 60, find x *and* y satisfying $d = 32x + 60y$.

Ex 2.10 'a' *and* 'b' are two positive integers such that $a^b \times b^a = 800$. Find a *and* b.

EXERCISE 2.2

3. Find the HCF of 252525 and 363636

4. If $13824 = 2^a \times 3^b$, then find a and b.

5. If $p_1^{x_1} \times p_2^{x_2} \times p_3^{x_3} \times p_4^{x_4} = 113400$ where $p_1, p_2, p_3, p_4,$ are primes in ascending order and $x_1, x_2, x_3, x_4,$ are integers, find the value of $p_1, p_2, p_3, p_4,$ and x_1, x_2, x_3, x_4.

7. Find the greatest number consisting of 6 digits which is exactly divisible by 24, 15, 36?

8. What is the smallest number that when divided by three numbers such as 35, 56 and 91 leaves remainder 7 in each case?

9. Find the least number that is divisible by the first ten natural numbers.

Ex 2.11 Find the remainders when 70004 and 778 is divided by 7.

EXERCISE 2.3

8. Prove that $2^n + 6 \times 9^n$ is always divisible by 7 for any positive integer n.

MKS TAMIL FRIENDS

Subscribe more Us YouTube/ MKS TAMIL FRIENDS

9. Find the remainder when 2^{81} is divided by 17.

10. The duration of flight travel from Chennai to London through British Airlines is approximately 11 hours. The airplane begins its journey on Sunday at 23:30 hours. If the time at Chennai is four and half hours ahead to that of London's time, then find the time at London, when will the flight lands at London Airport.

Ex 2.27 Determine the general term of an A.P. whose 7th term is -1 and 16th term is 17.

Ex 2.28 If l^{th}, m^{th} and n^{th} terms of an A.P. are x,y,z respectively, then show that

(i) $x(m-n)+y(n-l)+z(l-m)=0$ (ii) $(x-y)n+(y-z)l+(z-x)m=0$.

Ex 2.29 In an A.P. sum of four consecutive terms is 28 and their sum of their squares is 276. Find the four numbers.

Ex 2.30 A mother divides Rs.207 into three parts such that the amount are in A.P and gives it to her three children. The product of the two least amounts that the children had Rs.4623. Find the amount received by each child.

EXERCISE 2.5

11. The sum of 3 consecutive terms that are in A.P.is 27 and their product is 288. Find the 3 terms.

12. The ratio of 6th and 8th term of an A.P. is 7:9. Find the ratio of 9th term to 13th term.

13. In a winter season let us take the temperature of Ooty from Monday to Friday to be in A.P. The sum of temperatures from Monday to Wednesday is 0°C and the sum of the temperatures from Wednesday to Friday is 18°C. Find the temperature on each of the five days.

14. Priya earned Rs.15,000 in the first month. Thereafter her salary increased by Rs.1500 per year. Her expenses are Rs.13,000 during the first year and the expenses increases by Rs.900 per year. How long will it take for her to save Rs.20,000 per month.

Ex 2.32 Find the sum of 0.40+0.43+0.46+…+1.

Ex 2.33 How many terms of the series 1+5+9+… must be taken so that their sum is 190?

Ex 2.34 The 13th term of an A.P. is 3 and the sum of first 13 terms is 234. Find the common difference and the sum of first 21 terms.

Ex 2.36: Find the sum of all natural numbers between 300 and 600 which are divisible by 7.

Ex 2.37:

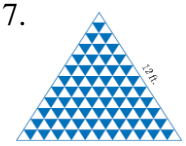

A mosaic is designed in the shape of an equilateral triangle, 12 ft on each side. Each tile in the mosaic in the shape of an equilateral triangle of 12 inch side. The tiles are alternate in colour as shown in the figure. Find the number of tiles of each colour and total number of tiles in the mosaic.

Ex 2.39 The sum of first n, 2n and 3n terms of an A.P are S_1, S_2 and S_3 respectively. Prove that $S_3 = 3(S_2-S_1)$.

MKS TAMIL FRIENDS

EXERCISE 2.6

4. The sum of first n terms of a certain series is given as $2n^2 - 3n$. Show that the series is an A.P.

5. The 104th term and 4th term of an A.P. are 125 and 0. Find the sum of first 35 terms.

6. Find the sum of all odd positive integers less than 450.

7. Find the sum of all natural numbers between 602 and 902 which are not divisible by 4.

8. Raghu wish to buy a laptop. He can buy it by paying Rs.40,000 cash or by giving it in 10 instalments as Rs.4,800 in the first month, Rs.4,750 in the second month, Rs.4,700 in the third month and so on. If he pays the money in this fashion, find (i) total amount paid in 10 instalments. (ii) how much extra amount that he has to pay than the cost?

10. A brick staircase has a total of 30 steps. The bottom step requires 100 bricks. Each successive step requires two bricks less than the previous step. (i) How many bricks are required for the top most step? (ii) how much bricks are required to build the stair case?

11. If $S_1, S_2, S_3, \ldots\ldots S_m$ are the sums of n terms of m A.P.'s whose first terms are 1,2,3,…,m and whose common differences are 1,3,5,…,(2m – 1) respectively, then show that

$$S_1 + S_2 + S_3 + \cdots + S_m = \frac{1}{2}mn(mn+1).$$

Subscribe more Us YouTube/ MKS TAMIL FRIENDS

12. Find the sum $[\frac{a-b}{a+b} + \frac{3a-2b}{a+b} + \frac{5a-3b}{a+b} + \cdots to\ 12\ terms]$.

Ex 2.43 In a G.P., the 4th term is $\frac{8}{9}$ and the 7th term is $\frac{64}{243}$. Find the G.P.

Ex 2.44 The product of three consecutive terms of a G.P. is 343 and their sum is $\frac{91}{3}$. Find the 3 terms.

Ex 2.45 The present value of a machine is Rs.40,000 and its value depreciates each year by 10%. Find the estimated value of the machine in the 6th year.

EXERCISE 2.7

6. In a G.P. and 9th term is 32805 and 6th term is 1215. Find the 12th term.

7. Find the 10th term of a G.P. whose 8th term is 768 and the common ratio is 2.

9. In a G.P. the product of three consecutive terms is 27 and the sum of the product of two terms taken at a time is $\frac{57}{2}$. Find the three terms.

10. A man joined a company as Assistant Manager. The company gave him a starting salary of Rs.60,000 and agreed to increase his salary 5% annually. What will be his salary after 5 years?

11. Sivamani is attending an interview for a job and the company gave two offers to him.
Offer A: Rs.20,000 to start with followed by a guaranteed annual increase of 6% for the first 5 yrs.
Offer B: Rs.22,000 to start with followed by a guaranteed annual increase of 3% for the first 5 yrs.
What is his salary in the 4th year with respect to the offers A and B?

12. If a,b,c are three consecutive terms of an A.P. and *x, y, z* are three consecutive terms of a G.P. then prove that $x^{b-c} \cdot y^{c-a} \cdot z^{a-b} = 1$.

Ex 2.51 Find the sum to n terms of the series 5 + 55 + 555 + …

Ex 2.52 Find the least positive integer *n* such that $1+6+6^2+\ldots+6^n > 5000$.

Ex 2.53 A person saved money every year, half as much as he could in the previous year. If he had totally saved Rs.7875 in 6 years then how much did he save in the first year?

EXERCISE 2.8

6. Find the sum to n terms of the series
(i) 0.4 + 0.44 + 0.444 + … to *n* terms (ii) 3 + 33 + 333 + … to *n* terms.

7. Find the sum of the Geometric series 3+ 6 + 12 + … + 1536.

8. Kumar writes a letter to four of his friends. He asks each one of them to copy the letter and mail to four different persons with the instruction that they continue the process similarly. Assuming that the process is unaltered and it costs Rs.2 to mail one letter, find the amount spent on postage when 8th set of letters is mailed.

10. If $S_n = (x + y) + (x^2 + xy + y^2) + (x^3 + x^2y + xy^2 + y^3) + \ldots$ n terms then prove that

$$(x - y)S_n = \left[\frac{x^2(x^n-1)}{x-1} - \frac{y^2(y^n-1)}{y-1}\right]$$

EXERCISE 2.9

4. How many terms of the series $1^3 + 2^3 + 3^3 + \ldots$ should be taken to get the sum 14400?

5. The sum of the squares of the first n natural numbers is 285, while the sum of their cubes is 2025. Find the value of n.

6. Rekha has 15 square colour papers of sizes 10cm, 11cm, 12cm,…, 24cm. How much area can be decorated with these colour papers?

7. Find the sum of the series $(2^3 - 1) + (4^3 - 3^3) + (6^3 - 5^3) + \ldots$ to (i) n terms (ii) 8 terms.

UNIT EXERCISE – 2

2. A milk man has 175 litres of cow's milk and 105 litres of buffalo's milk. He wishes to sell the milk by filling the two types of milk in cans of equal capacity. Calculate the following (i) Capacity of a can (ii) Number of cans of cow's milk (iii) Number of cans of buffalo's milk.

3. When the positive integers *a, b* and *c* are divided by 13 the respective remainders are 9,7 and 10. Find the remainder when $a+2b+3c$ is divided by 13.

MKS TAMIL FRIENDS

Subscribe more Us YouTube/ MKS TAMIL FRIENDS

5. If $(m+1)^{th}$ term of an A.P. is twice the $(n+1)^{th}$ term, then prove that $(3m+1)^{th}$ term is twice the $(m+n+1)^{th}$ term.

7. Two A.P.'s have the same common difference. The first term of one A.P. is 2 and that of the other is 7. Show that the difference between their 10th terms is the same as the difference between their 21st terms, which is the same as the difference between any two corresponding terms.

8. A man saved Rs.16,500 in ten years. In each year after the first he saved Rs.100 more than he did in the preceding year. How much did he save in the first year?

9. Find the G.P. in which the 2nd term is $\sqrt{6}$ and the 6th term is $9\sqrt{6}$.

10. The value of a motor cycle depreciates at the rate of 15% per year. What will be the value of the motor cycle 3 year hence, which is now purchased for Rs.45,000.

****

UNIT-3 - ALGEBRA
TWO MARKS

Ex 3.1 The father's age is six times his son's age. Six years hence the age of father will be four times his son's age. Find the present ages (in years) of the son and father.

Ex 3.2 Solve $2x - 3y = 6$, $x + y = 1$

Ex 3.12 Find the LCM of the following (i) $8x^4y^2$, $48x^2y^4$ (ii) $5x - 10$, $5x^2 - 20$
(iii) x^4-1, x^2-2x+1 (iv) $x^3 - 27$, $(x-3)^2$, x^2-9

EXERCISE 3.2

2. Find the LCM of the given expressions (i) $4x^2y$, $8x^3y^2$ (ii) $-9a^3b^2$, $12a^2b^2c$
(iii) $16m$, $-12m^2n^2$, $8n^2$ (iv) p^2-3p+2, p^2-4 (v) $2x^2-5x-3$, $4x^2-36$
(vi) $(2x^2-3xy)^2$, $(4x-6y)^3$, $8x^3-27y^3$

EXERCISE 3.3

1. Find the LCM and GCD for the following and verify that $f(x) \times g(x) = \text{LCM} \times \text{GCD}$
(i) $21x^2y$, $35xy^2$ (ii) $(x^3-1)(x+1)$, (x^3+1) (iii) (x^2y+xy^2), (x^2+xy)

Ex 3.13 Reduce the rational expressions to its lowest form (i) $\frac{x-3}{x^2-9}$ (ii) $\frac{x^2-16}{x^2+8x+16}$

Ex 3.14 Find the excluded values of the following expressions (if any).
(i) $\frac{x+10}{8x}$ (ii) $\frac{7p+2}{8p^2+13p+5}$ (iii) $\frac{x}{x^2+1}$

EXERCISE 3.4

1. Reduce each of the following rational expressions to its lowest form
(i) $\frac{x^2-1}{x^2+x}$ (ii) $\frac{x^2-11x+18}{x^2-4x+4}$ (iii) $\frac{9x^2+81x}{x^3+8x^2-9x}$ (iv) $\frac{p^2-3p-40}{2p^3-24p^2+64p}$

2. Find the excluded values, if any of the following expressions.
(i) $\frac{y}{y^2-25}$ (ii) $\frac{t}{t^2-5t+6}$ (iii) $\frac{x^2+6x+8}{x^2+x-2}$ (iv) $\frac{x^3-27}{x^3+x^2-6x}$

Ex 3.15 (i) Multiply $\frac{x^3}{9y^2}$ by $\frac{27y}{x^5}$ (ii) Multiply $\frac{x^4b^2}{x-1}$ by $\frac{x^2-1}{a^4b^3}$

Ex 3.16 Find (i) $\frac{14x^4}{y} \div \frac{7x}{3y^4}$ (ii) $\frac{x^2-16}{x+4} \div \frac{x-4}{x+4}$ (iii) $\frac{16x^2-2x-3}{3x^2-2x-1} \div \frac{8x^2+11x+3}{3x^2-11x-4}$

MKS TAMIL FRIENDS

Subscribe more Us YouTube/ MKS TAMIL FRIENDS

EXERCISE 3.5

1. Simplify (i) $\frac{4x^2y}{2z^2} \times \frac{6xz^3}{20y^4}$ (ii) $\frac{p^2-10p+21}{p-7} \times \frac{p^2+p-12}{(p-3)^2}$ (iii) $\frac{5t^3}{4t-8} \times \frac{6t-12}{10t}$

2. Simplify (i) $\frac{x+4}{3x+4y} \times \frac{9x^2-16y^2}{2x^2+3x-20}$ (ii) $\frac{x^3-y^3}{3x^2+9xy+6y^2} \times \frac{x^2+2xy+y^2}{x^2-y^2}$

3. Simplify (i) $\frac{2a^2+5a+3}{2a^2+7a+6} \div \frac{a^2+6a+5}{-5a^2-35a-50}$ (ii) $\frac{b^2+3b-28}{b^2+4b+4} \div \frac{b^2-49}{b^2-5b-14}$

(iii) $\frac{x+2}{4y} \div \frac{x^2-x-6}{12y^2}$ (iv) $\frac{12t^2-22t+8}{3t} \div \frac{3t^2+2t-8}{2t^2+4t}$

Ex 3.17 Find $\frac{x^2+20x+36}{x^2-3x-28} - \frac{x^2+12x+4}{x^2-3x-28}$

EXERCISE 3.6

1. Simplify (i) $\frac{x(x+1)}{x-2} + \frac{x(1-x)}{x-2}$ (ii) $\frac{x+2}{x+3} + \frac{x-1}{x-2}$ *(iii)* $\frac{x^3}{x-y} + \frac{y^3}{y-x}$

2. Simplify (i) $\frac{(2x+1)(x-2)}{x-4} - \frac{(2x^2-5x+2)}{x-4}$ (ii) $\frac{4x}{x^2-1} - \frac{x+1}{x-1}$

3. Subtract $\frac{1}{x^2+2}$ from $\frac{2x^3+x^2+3}{(x^2+2)^2}$

4. Which rational expression should be subtracted from $\frac{x^2+6x+8}{x^3+8}$ to get $\frac{3}{x^2-2x+4}$

7. Pari needs 4 hours to complete a work. His friend Yuvan needs 6 hours to complete the same work. How long will it take to complete if they work together?

Ex 3.19 Find the square root of the following expressions

(i) $256(x-a)^8(x-b)^4(x-c)^{16}(x-d)^{20}$ (ii) $\frac{144a^8b^{12}c^{16}}{81f^{12}g^4h^{14}}$

Ex 3.20 Find the square root of the following expressions (i) $16x^2 + 9y^2 - 24xy + 24x - 18y + 9$

(ii) $(6x^2 + x - 1)(3x^2 + 2x - 1)(2x^2 + 3x + 1)$

EXERCISE 3.7

1. Find the square root of the following rational expressions (i) $\frac{400x^4y^{12}z^{16}}{100x^8y^4z^4}$

(ii) $\frac{7x^2+2\sqrt{14}x+2}{x^2-\frac{1}{2}x+\frac{1}{16}}$ (iii) $\frac{121\,(a+b)^8\,(x+y)^8\,(b-c)^8}{81(b-c)^4(a-b)^{12}(b-c)^4}$

2. Find the square root of the following (i) $4x^2+20x+25$ (ii) $9x^2 - 24xy+30xz - 40yz+25z^2+16y^2$

(iii) $1+\frac{1}{x^6}+\frac{2}{x^3}$

Ex 3.24 Find the zeros of the quadratic expression $x^2+8x+12$

Ex 3.25 Write down the quadratic equation in general form for which sum and product of the roots are given below. (i) 9,14 (ii) $\frac{-7}{2}, \frac{5}{2}$ (iii) $\frac{-3}{5}, \frac{-1}{2}$

Ex 3.26 Find the sum and product of the roots for each of the following quadratic equations:

(i) $x^2+8x - 65 = 0$ (ii) $2x^2+5x+7 = 0$ (iii) $k\,x^2 - k^2x - 2k^3=0$

EXERCISE 3.9

1. Determine the quadratic equations, whose sum and product of roots are

(i) $-9,20$ (ii) $\frac{5}{3}, 4$ (iii) $\frac{-3}{2}, -1$ (iv) $-(2-a)^2, (a+5)^2$

MKS TAMIL FRIENDS

Subscribe more Us YouTube/ MKS TAMIL FRIENDS

2. Find the sum and product of the roots for each of the following quadratic equations

(i) $x^2+3x-28=0$ (ii) $x^2+3x=0$ (iii) $3+\frac{1}{a}=\frac{10}{a^2}$ (iv) $3y^2-y-4=0$

Ex 3.27 Solve : $2x^2-2\sqrt{6}\,x+3=0$

Ex 3.28 Solve : $2m^2+19m+30=0$

Ex 3.29 Solve : $x^4-13x^2+42=0$

EXERCISE 3.10

1. Solve the following quadratic equations by factorization method (i) $4x^2-7x-2=0$

(ii) $3(p^2-6)=p(p+5)$ (iii) $\sqrt{a(a-7)}=3\sqrt{2}$ (iv) $\sqrt{2}x^2+7x+5\sqrt{2}=0$ (v) $2x^2-x+\frac{1}{8}=0$

Ex 3.31 Solve : $x^2-3x-2=0$

Ex 3.32 Solve : $2x^2-x-1=0$

EXERCISE 3.11

1. Solve the following quadratic equations by completing the square method

(i) $9x^2-12x+4=0$ (ii) $\frac{5x+7}{x-1}=3x+2$

2. Solve the following quadratic equations by formula method. (i) $2x^2-5x+2=0$

(ii) $\sqrt{2}f^2-6f+3\sqrt{2}=0$ (iii) $3y^2-20y-23=0$ (iv) $36y^2-12ay+(a^2-b^2)=0$

Ex 3.37 : The product of Kumaran's age (in years) two years ago and his age four years from now is one more than twice his present age. What is his present age?

EXERCISE 3.12

1. If the difference between a number and its reciprocal is $\frac{24}{5}$, find the number.

4. A girl is twice as old as her sister. Five years hence, the product of their ages (in years) will be 375. Find their present ages.

10. The hypotenuse of a right angled triangle is 25 cm and its perimeter 56cm. find the length of the smallest side.

Ex 3.41 Determine the nature of roots for the following quadratic equations

(i) $x^2-x-20=0$ (ii) $9x^2-24x+16=0$ (iii) $2x^2-2x+9=0$

Ex 3.42 (i) Find the values of 'k' for which the quadratic equation $kx^2-(8k+4)x+81=0$ has real and equal roots? (ii)Find the values of 'k' such that quadratic equation $(k+9)x^2+(k+1)x+1=0$ has no real roots?

Ex 3.43 Prove that the equation $x^2(p^2+q^2)+2x(pr+qs)+r^2+s^2=0$ has no real roots. If $ps=qr$, then show that the roots are real and equal.

EXERCISE 3.13

1. Determine the nature of the roots for the following quadratic equations

(i)$15x^2+11x+2=0$ (ii) $x^2-x-1=0$ (iii) $\sqrt{2}\,t^2-3t+3\sqrt{2}=0$

(iv) $9y^2-6\sqrt{2}\,y+2=0$ (v) $9a^2b^2x^2-24abcdx+16c^2d^2=0$, $a\neq0$, $b\neq0$.

2. Find the value(s) of 'k' for which the roots of the following equations are real and equal.

(i) $(5k-6)x^2+2kx+1=0$ (ii) $kx^2+(6k+2)x+16=0$

Ex 3.44 If the difference between the roots of the equation $x^2-13x+k=0$ is 17 find k.

EXERCISE 3.14

1. Write each of the following expression in terms of $\alpha+\beta$ and $\alpha\beta$.

(i) $\frac{\alpha}{3\beta}+\frac{\beta}{3\alpha}$ (ii) $\frac{1}{\alpha^2\beta}+\frac{1}{\beta^2\alpha}$ (iii) $(3\alpha-1)(3\beta-1)$ (iv) $\frac{\alpha+3}{\beta}+\frac{\beta+3}{\alpha}$

5. If one root of the equation $2y^2-ay+64=0$ is twice the other, then find the values of a.

6. If the root of the equation $3x^2+kx+81=0$ (having real roots) is the square of the other then find k.

MKS TAMIL FRIENDS

Subscribe more Us YouTube/ MKS TAMIL FRIENDS

Ex 3.53 Consider the following information regarding the number of men and women working in three factories I,II and III. Represent the above information in the form of a matrix. What does the entry in the second row and first column represent?

Factory	Men	Women
I	23	18
II	47	36
III	15	16

Ex 3.54 If a matrix has 16 elements, what are the possible orders it can have?

Ex 3.55 Construct a 3×3 matrix whose elements are $a_{ij} = i^2 j^2$.

Ex 3.56 Find the value of *a, b, c, d* from the equation $\begin{pmatrix} a-b & 2a+c \\ 2a-b & 3c+d \end{pmatrix} = \begin{pmatrix} 1 & 5 \\ 0 & 2 \end{pmatrix}$

EXERCISE 3.16

1. In the matrix A= $\begin{pmatrix} 8 & 9 & 4 & 3 \\ -1 & \sqrt{7} & \frac{\sqrt{3}}{2} & 5 \\ 1 & 4 & 3 & 0 \\ 6 & 8 & -11 & 1 \end{pmatrix}$ Write (i) The number of elements (ii) The order of the matrix (iii) Write the elements $a_{22}, a_{23}, a_{24}, a_{34}, a_{43}, a_{44}$.

2. If a matrix has 8 elements, what are the possible orders it can have? What if it has 6 elements?

3. Construct a 3×3 matrix whose elements are given by (i) a_{ij}=|i−2j| (ii) $a_{ij} = \frac{(i+j)^3}{3}$

4. If A= $\begin{pmatrix} 5 & 4 & 3 \\ 1 & -7 & 9 \\ 3 & 8 & 2 \end{pmatrix}$, then find the transpose of A.

5. If A = $\begin{pmatrix} \sqrt{7} & -3 \\ -\sqrt{5} & 2 \\ \sqrt{3} & -5 \end{pmatrix}$, then find the transpose of –A.

6. If A = $\begin{pmatrix} 5 & 2 & 2 \\ -\sqrt{17} & 0.7 & \frac{5}{2} \\ 8 & 3 & 1 \end{pmatrix}$, then verify $(A^T)^T$=A.

7. Find the values of *x,y* and *z* from the following equations

(i) $\begin{pmatrix} 12 & 3 \\ x & \frac{3}{2} \end{pmatrix} = \begin{pmatrix} y & z \\ 3 & 5 \end{pmatrix}$ (ii) $\begin{pmatrix} x+y & 2 \\ 5+z & xy \end{pmatrix} = \begin{pmatrix} 6 & 2 \\ 5 & 8 \end{pmatrix}$ (iii) $\begin{pmatrix} x+y+z \\ x+z \\ y+z \end{pmatrix} = \begin{pmatrix} 9 \\ 5 \\ 7 \end{pmatrix}$

Ex 3.57 If A = $\begin{pmatrix} 1 & 2 & 3 \\ 4 & 5 & 6 \\ 7 & 8 & 9 \end{pmatrix}$, B = $\begin{pmatrix} 1 & 7 & 0 \\ 1 & 3 & 1 \\ 2 & 4 & 0 \end{pmatrix}$ find A+B.

Ex 3.58 Two examinations were conducted for three groups of students namely group 1, group 2, group 3 and their data on average of marks for the subjects Tamil, English, Science and Mathematics are given below in the form of matrices A and B. Find the total marks of both the examinations for all the three groups.

$$A = \begin{array}{c} \\ Group\ 1 \\ Group\ 2 \\ Group\ 3 \end{array} \begin{array}{c} \begin{array}{cccc} \text{Tamil} & \text{English} & \text{Science} & \text{Mathematics} \end{array} \\ \begin{pmatrix} 22 & 15 & 14 & 23 \\ 50 & 62 & 21 & 30 \\ 53 & 80 & 32 & 40 \end{pmatrix} \end{array}$$

$$B = \begin{array}{c} \\ Group\ 1 \\ Group\ 2 \\ Group\ 3 \end{array} \begin{array}{c} \begin{array}{cccc} \text{Tamil} & \text{English} & \text{Science} & \text{Mathematics} \end{array} \\ \begin{pmatrix} 20 & 38 & 15 & 40 \\ 18 & 12 & 17 & 80 \\ 81 & 47 & 52 & 18 \end{pmatrix} \end{array}$$

Ex 3.59 If A= $\begin{pmatrix} 1 & 3 & -2 \\ 5 & -4 & 6 \\ -3 & 2 & 9 \end{pmatrix}$, B = $\begin{pmatrix} 1 & 8 \\ 3 & 4 \\ 9 & 6 \end{pmatrix}$, find A+B.

Subscribe more Us YouTube/ MKS TAMIL FRIENDS

Ex 3.60 If A = $\begin{pmatrix} 7 & 8 & 6 \\ 1 & 3 & 9 \\ -4 & 3 & -1 \end{pmatrix}$, B = $\begin{pmatrix} 4 & 11 & -3 \\ -1 & 2 & 4 \\ 7 & 5 & 0 \end{pmatrix}$ then find 2A+B.

Ex 3.61 If A = $\begin{pmatrix} 5 & 4 & -2 \\ \frac{1}{2} & \frac{3}{4} & \sqrt{2} \\ 1 & 9 & 4 \end{pmatrix}$, B = $\begin{pmatrix} -7 & 4 & -3 \\ \frac{1}{4} & \frac{7}{2} & 3 \\ 5 & -6 & 9 \end{pmatrix}$, find 4A – 3B.

Ex 3.62 Find the value of *a, b, c, d, x, y* from the following matrix equation.

$$\begin{pmatrix} d & 8 \\ 3b & a \end{pmatrix} + \begin{pmatrix} 3 & a \\ -2 & -4 \end{pmatrix} = \begin{pmatrix} 2 & 2a \\ b & 4c \end{pmatrix} + \begin{pmatrix} 0 & 1 \\ -5 & 0 \end{pmatrix}$$

Ex 3.63 If A = $\begin{pmatrix} 1 & 8 & 3 \\ 3 & 5 & 0 \\ 8 & 7 & 6 \end{pmatrix}$, B = $\begin{pmatrix} 8 & -6 & -4 \\ 2 & 11 & -3 \\ 0 & 1 & 5 \end{pmatrix}$, C = $\begin{pmatrix} 5 & 3 & 0 \\ -1 & -7 & 2 \\ 1 & 4 & 3 \end{pmatrix}$

compute the following : (i) 3A+2B – C (ii) $\frac{1}{2}$ A – $\frac{3}{5}$B.

EXERCISE 3.17

1. If A = $\begin{pmatrix} 1 & 9 \\ 3 & 4 \\ 8 & -3 \end{pmatrix}$, B = $\begin{pmatrix} 5 & 7 \\ 3 & 3 \\ 1 & 0 \end{pmatrix}$ then verify that (i) A+B = B+A (ii) A + (–A) = (–A) + A = O

4. If A= $\begin{pmatrix} 0 & 4 & 9 \\ 8 & 3 & 7 \end{pmatrix}$, B = $\begin{pmatrix} 7 & 3 & 8 \\ 1 & 4 & 9 \end{pmatrix}$, find the value of (i) B – 5A (ii) 3A – 9B.

5. Find the values of *x,y,z* if (i)$\begin{pmatrix} x-3 & 3x-z \\ x+y+7 & x+y+z \end{pmatrix} = \begin{pmatrix} 1 & 0 \\ 1 & 6 \end{pmatrix}$ (ii)$(x \;\; y-z \;\; z+3) + (y \;\; 4 \;\; 3) = (4 \;\; 8 \;\; 16)$

Ex 3.64 If A= $\begin{pmatrix} 1 & 2 & 0 \\ 3 & 1 & 5 \end{pmatrix}$ B= $\begin{pmatrix} 8 & 3 & 1 \\ 2 & 4 & 1 \\ 5 & 3 & 1 \end{pmatrix}$, find AB.

Ex 3.65 If A= $\begin{pmatrix} 2 & 1 \\ 1 & 3 \end{pmatrix}$ B= $\begin{pmatrix} 2 & 0 \\ 1 & 3 \end{pmatrix}$, find AB and BA. Check if AB=BA.

Ex 3.66 If A=$\begin{pmatrix} 2 & -2\sqrt{2} \\ \sqrt{2} & 2 \end{pmatrix}$ and B=$\begin{pmatrix} 2 & 2\sqrt{2} \\ -\sqrt{2} & 2 \end{pmatrix}$, show that A and B satisfy commutative property with respect to matrix multiplication.

Ex 3.67 Solve $\begin{pmatrix} 2 & 1 \\ 1 & 2 \end{pmatrix}\begin{pmatrix} x \\ y \end{pmatrix} = \begin{pmatrix} 4 \\ 5 \end{pmatrix}$

EXERCISE 3.18

1. Find the order of the product matrix AB if

	(i)	(ii)	(iii)	(iv)	(v)
Orders of A	3x3	4x3	4x2	4x5	1x1
Orders of B	3x3	3x2	2x2	5x1	1x3

2. If A is of order *p* x *q* and B is of order *q* x *r* what is the order of AB and BA?

3. A has '*a*' rows and '*a*+3' columns. B has '*b*' rows and '17 – *b* ' columns and if both products AB and BA exist, find *a,b*?

6. Show that the matrices A=$\begin{pmatrix} 1 & 2 \\ 3 & 1 \end{pmatrix}$, B=$\begin{pmatrix} 1 & -2 \\ -3 & 1 \end{pmatrix}$ satisfy commutative property AB=BA.

9. If A=$\begin{pmatrix} \cos\theta & sin\theta \\ -sin\theta & cos\theta \end{pmatrix}$ prove that AA^T=I.

10. Verify that A^2=I when A = $\begin{pmatrix} 5 & -4 \\ 6 & -5 \end{pmatrix}$.

FIVE MARKS

Ex 3.3 Solve the following system of linear equations in three variables

$3x - 2y + z = 2, \quad 2x + 3y - z = 5, \quad x + y + z = 6.$

Ex 3.4 In an interschool athletic meet, with 24 individual events, securing a total of 56 points, a first place secures 5 points, a second place secures 3 points and a third place secures 1 point. Having as many third place finishers as first and second place finishers, find how many athletes finished in each place.

Ex 3.5 Solve $x + 2y - z = 5; \quad x - y + z = -2; \quad -5x - 4y + z = -11$

MRS TAMIL FRIENDS

Subscribe more Us YouTube/ MKS TAMIL FRIENDS

Ex 3.6 Solve $3x + y - 3z = 1$; $-2x - y + 2z = 1$; $-x - y + z = 2$.

Ex 3.7 Solve $\frac{x}{2} - 1 = \frac{y}{6} + 1 = \frac{z}{7} + 2$; $\frac{y}{3} + \frac{z}{2} = 13$

Ex 3.8 Solve $\frac{1}{2x} + \frac{1}{4y} - \frac{1}{3z} = \frac{1}{4}$; $\frac{1}{x} = \frac{1}{3y}$; $\frac{1}{x} - \frac{1}{5y} + \frac{4}{z} = 2\frac{2}{15}$

Ex 3.9 The sum of thrice the first number, second number and twice the third number is 5. If thrice the second number is subtracted from the sum of first number and thrice the third we get 2. If the third number is subtracted from the sum of twice the first, thrice the second, we get 1. Find the numbers.

EXERCISE - 3.1

1. Solve the following system of linear equations in three variables.

(i) $x + y + z = 5$; $2x - y + z = 9$; $x - 2y + 3z = 16$

(ii) $\frac{1}{x} - \frac{2}{y} + 4 = 0$; $\frac{1}{y} - \frac{1}{z} + 1 = 0$; $\frac{2}{z} + \frac{3}{x} = 14$

(iii) $x + 20 = \frac{3y}{2} + 10 = 2z + 5 = 110 - (y + z)$

2. Discuss the nature of solution of the following system of equations.

(i) $x + 2y - z = 6$; $-3x - 2y + 5z = -12$; $x - 2z = 3$

(ii) $2y + z = 3(-x + 1)$; $-x + 3y - z = -4$; $3x + 2y + z = -\frac{1}{2}$

(iii) $\frac{y+z}{4} = \frac{z+x}{3} = \frac{x+y}{2}$; $x + y + z = 27$

3. Vani, her father and her grandfather have an average age of 53. One-half of her grandfather's age plus one-third of her father's age plus on fourth of Vani's age is 65. Four years ago, if Vani's grandfather was four times as old as Vani then how old are they all now?

4. The sum of the digits of a three-digit number is 11. If the digits are reversed, the new number is 46 more than five times the former number. If the hundreds digit plus twice the tens digit is equal to the units digit, then find the original three digit number?

5. There are 12 pieces of five, ten and twenty rupee currencies whose total value is Rs.105. When first 2 sorts are interchanged in their numbers its value will be increased by Rs.20. Find the number of currencies in each sort .

Ex 3.10 Find the GCD of the polynomials $x^3 + x^2 - x + 2$ and $2x^3 - 5x^2 + 5x - 3$.

Ex 3.11 Find the GCD of $6x^3 - 30x^2 + 60x - 48$ and $3x^3 - 12x^2 + 21x - 18$.

EXERCISE - 3.2

1. Find the GCD of the given polynomials (i) $x^4 + 3x^3 - x - 3$, $x^3 + x^2 - 5x + 3$

(ii) $x^4 - 1$, $x^3 - 11x^2 + x - 11$ (iii) $3x^4 + 6x^3 - 12x^2 - 24x$, $4x^4 + 14x^3 + 8x^2 - 8x$

(iv) $3x^3 + 3x^2 + 3x + 3$, $6x^3 + 12x^2 + 6x + 12$

EXERCISE - 3.3

2. Find the LCM of the each pair of the following polynomials

(i) $a^2 + 4a - 12$, $a^2 - 5a + 6$ whose GCD is a− 2. **(ii)** $x^4 - 27a^3x$, $(x - 3a)^2$ whose GCD is $(x - 3a)$

3. Find the GCD of each pair of the following polynomials.

(i) $12(x^4 - x^3)$, $8(x^4 - 3x^3 + 2x^2)$ whose LCM is $24x^3(x - 1)(x - 2)$

(ii) $(x^3 + y^3)$, $(x^4 + x^2y^2 + y^4)$ whose LCM is $(x^3 + y^3)(x^2 + xy + y^2)$

4. Given the LCM and GCD of the two polynomials p(x) and q(x) find the unknown polynomial in the following table.

S No	LCM	GCD	$p(x)$	$q(x)$
i	$a^3 - 10a^2 + 11a + 70$	$a - 7$	$a^2 - 12a + 35$	
ii	$(x^2 + y^2)(x^4 + x^2y^2 + y^4)$	$(x^2 - y^2)$		$(x^4 - y^4)(x^2 + y^2 - xy)$

Subscribe more Us YouTube/ MKS TAMIL FRIENDS

EXERCISE - 3.5

4. If $x = \frac{a^2+3a-4}{3a^2-3}$ and $y = \frac{a^2+2a-8}{2a^2-2a-4}$ find the value of x^2y^{-2}.

5. If a polynomial $p(x) = x^2 - 5x - 14$ is divided by another polynomial $q(x)$, we get $\frac{x-7}{x+2}$, find $q(x)$.

Ex 3.18 Simplify $\frac{1}{x^2-5x+6} + \frac{1}{x^2-3x+2} - \frac{1}{x^2-8x+15}$

EXERCISE - 3.6

5. If A= $\frac{2x+1}{2x-1}$, B= $\frac{2x-1}{2x+1}$, find $\frac{1}{A-B} - \frac{2B}{A^2-B^2}$.

6. If A = $\frac{x}{x+1}$, B = $\frac{1}{x+1}$, prove that $\frac{(A+B)^2+(A-B)^2}{A \div B} = \frac{2(x^2+1)}{x(x+1)^2}$.

8. Iniya bought 50kg of fruits consisting of apples and bananas. She paid twice as much per kg for the apple as she did for the banana. If Iniya bought Rs.1800 worth of apples and Rs.600 worth bananas, then how many kgs of each fruit did she buy?

Ex 3.20 Find the square root : $\left[\sqrt{15}\,x^2+(\sqrt{3}+\sqrt{10})\,x+\sqrt{2}\right]\left[\sqrt{5}\,x^2+(2\sqrt{5}+1)\,x+2\right]\left[\sqrt{3}\,x^2+(\sqrt{2}+2\sqrt{3})\,x+2\sqrt{2}\right]$

EXERCISE - 3.7

2. Find the square root of the following (iv) $(4x^2 - 9x+2)(7x^2 - 13x - 2)(28x^2 - 3x - 1)$

(v) $(2x^2 + \frac{17}{6}x+1)\,(\frac{3}{2}x^2+4x+2)\,(\frac{4}{3}x^2+\frac{11}{3}x+2)$

Ex 3.21 Find the square root of $64x^4 - 16x^3+17x^2 - 2x+1$

Ex 3.22 Find the square root of the expression $4\frac{x^2}{y^2} + 20\frac{x}{y} + 13 - 30\frac{y}{x} + 9\frac{y^2}{x^2}$

Ex 3.23 If $9x^4+12x^3+28x^2+ax+b$ is a perfect square, find the values of a and b.

EXERCISE - 3.8

1. Find the square root of the following polynomials by division method (i) $x^4 - 12x^3+42x^2 - 36x+9$
(ii) $37x^2 - 28x^3+4x^4+42x+9$ (iii) $16x^4+8x^2+1$ (iv) $121x^4 - 198x^3 - 183x^2+216x+144$

2. Find the square root of the expression $\frac{x^2}{y^2} - 10\frac{x}{y} + 27 - 10\frac{y}{x} + \frac{y^2}{x^2}$

3. Find the values of a and b if the following polynomials are perfect squares
(i) $4x^4 - 12x^3+37x^2+bx+a$ (ii) $ax^4+bx^3+361x^2+220x+100$

4. Find the values of m and n if the following expressions are perfect squares
(i) $\frac{1}{x^4} - \frac{6}{x^3} + \frac{13}{x^2} + \frac{m}{x} + n$ (ii) $x^4 - 8x^3 + mx^2 + nx + 16$

Ex 3.30 Solve : $\frac{x}{x-1} + \frac{x-1}{x} = 2\frac{1}{2}$

EXERCISE - 3.10

2. The number of volleyball games that must be scheduled in a league with n teams is given by $G(n) = \frac{n^2-n}{2}$ where each team plays with every other team exactly once. A league schedules 15 games. How many teams are in the league?

Ex 3.33 Solve : $x^2+2x - 2 = 0$ by formula method.

Ex 3.34 Solve : $2x^2 - 3x - 3 = 0$ by formula method.

Ex 3.35 Solve : $3p^2+2\sqrt{5}p - 5 = 0$ by formula method.

Ex 3.36 Solve : $pqx^2 - (p+q)^2 x + (p+q)^2 = 0$.

EXERCISE - 3.11

3. A ball rolls down a slope and travels a distance d = $t_2 - 0.75t$ feet in t seconds. Find the time when the distance travelled by the ball is 11.25 feet.

MKS TAMIL FRIENDS

Subscribe more Us YouTube/ MKS TAMIL FRIENDS

Ex 3.38 : A ladder 17 feet long is leaning against a wall. If the ladder, vertical wall and the floor from the bottom of the wall to the ladder form a right triangle, find the height of the wall where the top of the ladder meets if the distance between bottom of the wall to bottom of the ladder is 7 feet less than the height of the wall?

Ex 3.39: A flock of swans contained x^2 members. As the clouds gathered, 10x went to a lake and one-eighth of the members flew away to a garden. The remaining three pairs played about in the water. How many swans were there in total?

Ex 3.40: A passanger train takes 1 hr more than an express train to travel a distance of 240 km from Chennai to Virudhachalam. The speed of passenger train is less than that of an express train by 20 km per hour. Find the average speed of both the trains.

EXERCISE - 3.12

2. A garden measuring 12m by 16m is to have a pedestrian pathway that is 'w' meters wide installed all the way around so that it increases the total area to 285 m^2. What is the width of the pathway?

3. A bus covers a distance of 90 km at a uniform speed. Had the speed been 15km/hour more it would have taken 30 minutes less for the journey. Find the original speed of the bus.

5. A pole has to be erected at a point on the boundary of a circular ground of diameter 20m in such a way that the difference of its distances from two diametrically opposite fixed gates P and Q on the boundary is 4m. Is it possible to do so? If answer is yes at what distance from the two gates should the pole be erected?

6. From a group of $2x^2$ black bees, square root of half of the group went to a tree. Again eight-ninth of the bees went to the same tree. The remaining two got caught up in a fragrant lotus. How many bees were there in total?

7. Music is been played in two opposite galleries with certain group of people. In the first gallery a group of 4 singers were singing and in the second gallery 9 singers were singing. The two galleries are separated by the distance of 70m. Where should a person stand for hearing the same intensity of the singers voice? (Hint: The ratio of the sound intensity is equal to the square of the ratio of their corresponding distances)

8. There is a square field whose side is 10m. A square flower bed is prepared in its centre leaving a gravel path all round the flower bed. The total cost of laying the flower bed and gravelling the path at Rs.3 and Rs.4 per sq. metre respectively is Rs.364. Find the width of the gravel path.

9. Two women together took 100 eggs to a market, one had more than the other. Both sold them for the same sum of money. The first then said to the second: " If I had your eggs, I would have earned Rs.15", to which the second replied: " If I had your eggs, I would have earned Rs.6 $\frac{2}{3}$". How many eggs did each had in the beginning?

MKS TAMIL FRIENDS

EXERCISE - 3.13

3. If the roots of $(a-b)x^2+(b-c)x+(c-a)=0$ are real and equal, then prove that b, a, c are in A.P.

4. If a, b are real, then show that the roots of the equation $(a-b)x^2-6(a+b)x-9(a-b)=0$ are real and unequal.

5. If the roots of the equation $(c^2-ab)x^2-2(a^2-bc)x+b^2-ac=0$ are real and equal, prove that either $a=0$ (or) $a^3+b^3+c^3=3abc$.

Ex 3.45 If α *and* β are the roots of $x^2+7x+10=0$ find the values of (i) $(\alpha-\beta)$ (ii) $\alpha^2+\beta^2$ (iii) $\alpha^3-\beta^3$ (iv) $\alpha^4+\beta^4$ (v) $\frac{\alpha}{\beta}+\frac{\beta}{\alpha}$ (vi) $\frac{\alpha^2}{\beta}+\frac{\beta^2}{\alpha}$

Ex 3.46 If α, β are the roots of the equation $3x^2+7x-2=0$, find the values of (i) $\frac{\alpha}{\beta}+\frac{\beta}{\alpha}$ (ii) $\frac{\alpha^2}{\beta}+\frac{\beta^2}{\alpha}$.

Ex 3.47 If α, β are the roots of the equation $2x^2-x-1=0$, then form the equation whose roots are (i) $\frac{1}{\alpha}, \frac{1}{\beta}$ (ii) $\alpha^2\beta, \beta^2\alpha$ (iii) $2\alpha+\beta, 2\beta+\alpha$.

Subscribe more Us YouTube/ MKS TAMIL FRIENDS

EXERCISE - 3.14

2. The roots of the equation $2x^2 - 7x+5=0$ are α *and* β. Without solving for the roots, find

(i) $\frac{1}{\alpha}+\frac{1}{\beta}$ (ii) $\frac{\alpha}{\beta}+\frac{\beta}{\alpha}$ (iii) $\frac{\alpha+2}{\beta+2}+\frac{\beta+2}{\alpha+2}$

3. The roots of the equation $x^2+6x-4=0$ are α, β. Find the quadratic equation whose roots are

(i) α^2 *and* β^2 (ii) $\frac{2}{\alpha}$ *and* $\frac{2}{\beta}$ (iii) $\alpha^2\beta$ and $\beta^2\alpha$

4. If α, β are the roots of $7x^2+ax+2=0$ and if $\beta-\alpha=\frac{-13}{7}$. Find the value of a.

EXERCISE - 3.17

2. If A= $\begin{pmatrix}4 & 3 & 1\\ 2 & 3 & -8\\ 1 & 0 & -4\end{pmatrix}$, B= $\begin{pmatrix}2 & 3 & 4\\ 1 & 9 & 2\\ -7 & 1 & -1\end{pmatrix}$ and C = $\begin{pmatrix}8 & 3 & 4\\ 1 & -2 & 3\\ 2 & 4 & -1\end{pmatrix}$,
then verify that A+(B+C)=(A+B)+C.

3. Find X and Y if X+Y=$\begin{pmatrix}7 & 0\\ 3 & 5\end{pmatrix}$ and X – Y =$\begin{pmatrix}3 & 0\\ 0 & 4\end{pmatrix}$.

6. Find x and y if $x\begin{pmatrix}4\\ -3\end{pmatrix}+y\begin{pmatrix}-2\\ 3\end{pmatrix}=\begin{pmatrix}4\\ 6\end{pmatrix}$

7. Find the non-zero values of x satisfying the matrix equation

$$x\begin{pmatrix}2x & 2\\ 3 & x\end{pmatrix}+2\begin{pmatrix}8 & 5x\\ 4 & 4x\end{pmatrix}=2\begin{pmatrix}x^2+8 & 24\\ 10 & 6x\end{pmatrix}$$

8. Solve for x, y: $\begin{pmatrix}x^2\\ y^2\end{pmatrix}+2\begin{pmatrix}-2x\\ -y\end{pmatrix}=\begin{pmatrix}-5\\ 8\end{pmatrix}$

Ex 3.68 If A=$\begin{pmatrix}1 & -1 & 2\end{pmatrix}$, B= $\begin{pmatrix}1 & -1\\ 2 & 1\\ 1 & 3\end{pmatrix}$ and C = $\begin{pmatrix}1 & 2\\ 2 & -1\end{pmatrix}$ show that (AB)C = A(BC).

Ex 3.69 If A= $\begin{pmatrix}1 & 1\\ -1 & 3\end{pmatrix}$, B=$\begin{pmatrix}1 & 2\\ -4 & 2\end{pmatrix}$, C=$\begin{pmatrix}-7 & 6\\ 3 & 2\end{pmatrix}$ verify that A(B+C) = AB+AC.

Ex 3.70 If A= $\begin{pmatrix}1 & 2 & 1\\ 2 & -1 & 1\end{pmatrix}$ and B= $\begin{pmatrix}2 & -1\\ -1 & 4\\ 0 & 2\end{pmatrix}$ show that $(AB)^T = B^TA^T$.

EXERCISE - 3.18

4. If A= $\begin{pmatrix}2 & 5\\ 4 & 3\end{pmatrix}$, B=$\begin{pmatrix}1 & -3\\ 2 & 5\end{pmatrix}$ find AB, BA and check if AB = BA?

5. Given that A= $\begin{pmatrix}1 & 3\\ 5 & -1\end{pmatrix}$, B=$\begin{pmatrix}1 & -1 & 2\\ 3 & 5 & 2\end{pmatrix}$, C= $\begin{pmatrix}1 & 3 & 2\\ -4 & 1 & 3\end{pmatrix}$ verify that A(B+C) = AB+AC.

7. Let A = $\begin{pmatrix}1 & 2\\ 1 & 3\end{pmatrix}$, B = $\begin{pmatrix}4 & 0\\ 1 & 5\end{pmatrix}$, C = $\begin{pmatrix}2 & 0\\ 1 & 2\end{pmatrix}$ Show that (i) A(BC)=(AB)C (ii) (A – B)C = AC – BC (iii) $(A-B)^T = A^T - B^T$.

8. If A = $\begin{pmatrix}\cos\theta & 0\\ 0 & \cos\theta\end{pmatrix}$, B= $\begin{pmatrix}\sin\theta & 0\\ 0 & \sin\theta\end{pmatrix}$ then show that $A^2+B^2 = I$

11. If A=$\begin{pmatrix}a & b\\ c & d\end{pmatrix}$ and I = $\begin{pmatrix}1 & 0\\ 0 & 1\end{pmatrix}$ show that $A^2 - (a+d)A = (bc - ad)\, I_2$.

12. If A=$\begin{pmatrix}5 & 2 & 9\\ 1 & 2 & 8\end{pmatrix}$, B= $\begin{pmatrix}1 & 7\\ 1 & 2\\ 5 & -1\end{pmatrix}$ verify that $(AB)^T = B^TA^T$.

13. If A= $\begin{pmatrix}3 & 1\\ -1 & 2\end{pmatrix}$ show that $A^2 - 5A + 7I_2 = 0$

UNIT EXERCISE - 3

1. Solve $\frac{1}{3}(x+y-5) = y - z = 2x - 11 = 9 - (x+2z)$

2. One hundred and fifty students are admitted to a school. They are distributed over three sections A, B and C. If 6 students are shifted from section A to section C, the sections will have equal number

MKS TAMIL FRIENDS

Subscribe more Us YouTube/ MKS TAMIL FRIENDS

of students. If 4 times of students of section C exceeds the number of students of section A by the number of students in section B, find the number of students in the three sections.

3. In a three-digit number, when the tens and the hundreds digit are interchanged the new number is 54 more than three times the original number. If 198 is added to the number, the digits are reversed. The tens digit exceeds the hundreds digit by twice as that of the tens digit exceeds the unit digit. Find the original number.

4. Find the LCM of $xy(k^2+1)+k(x^2+y^2)$ and $xy(k^2-1)+k(x^2-y^2)$.

5. Find the GCD of the following by division algorithm $2x^4+13x^3+27x^2+23x+7$, x^3+3x^2+3x+1, x^2+2x+1.

6. Reduce the given rational expression to its lowest form (i) $\frac{x^{3a}-8}{x^{2a}+2x^a+4}$ (ii) $\frac{10x^3-25x^2+4x-10}{-4-10x^2}$

7. Simplify $\frac{\frac{1}{p}+\frac{1}{q+r}}{\frac{1}{p}-\frac{1}{q+r}} \times \left(1+\frac{q^2+r^2-p^2}{2qr}\right)$

8. Arul, Ravi and Ram working together can clean a store in 6 hours. Working alone, Ravi takes twice as long to clean the store as Arul does. Ram needs three times as long as Arul does. How long would it take each if they are working alone?

9. Find the square root of $289x^4-612x^3+970x^2-684x+361$.

10. Solve $\sqrt{y+1}+\sqrt{2y-5}=3$

11. A boat takes 1.6 hours longer to go 36 km up a river than down the river. If the speed of the water current is 4 km per hr, what is the speed of the boat in still water?

12. Is it possible to design a rectangular park of perimeter 320m and area 4800 m^2? If so find its length and breadth.

13. At t minutes past 2pm, the time needed to 3pm is 3 minutes less than $\frac{t^2}{4}$. Find t.

14. The number of seats in a row is equal to the total number of rows in a hall. The total number of seats in the hall will increase by 375 if the number of rows is doubled and the number of seats in each row is reduced by 5. Find the number of rows in the hall at the beginning.

15. If α *and* β are the roots of the polynomial $f(x)=x^2-2x+3$, find the polynomial whose roots are

(i) $\alpha+2, \beta+2$ (ii) $\frac{\alpha-1}{\alpha+1}, \frac{\beta-1}{\beta+1}$.

16. If -4 is a root of the equation $x^2+px-4=0$ and if the equation $x^2+px+q=0$ has equal roots, find the values of p and q.

17. Two farmers Senthil and Ravi cultivates three varieties of grains namely rice, wheat and ragi. if the sale (in Rs) of three varieties of grains by both the farmers in the month of April is given by the matrix. April sale in Rs.

$$A=\begin{array}{c} \begin{array}{ccc} \text{Rice} & \text{Wheat} & \text{Ragi} \end{array} \\ \begin{pmatrix} 500 & 1000 & 1500 \\ 2500 & 1500 & 500 \end{pmatrix} \end{array} \begin{array}{c} \\ Senthil \\ Ravi \end{array}$$

and the May month sale (Rs) is exactly twice as that of the April month sale for each variety. (i)What is the average sales of the months April and May. (ii) If the sales continues to increase in the same way in the successive months, what will be sales in the month of August?

18. If $\cos\theta\begin{pmatrix}\cos\theta & \sin\theta\\ -\sin\theta & \cos\theta\end{pmatrix}\times\sin\theta\begin{pmatrix}x & -\cos\theta\\ \cos\theta & x\end{pmatrix}=I_2$, find x.

19. Given $A=\begin{pmatrix}p & 0\\ 0 & 2\end{pmatrix}$ $B=\begin{pmatrix}0 & -q\\ 1 & 2\end{pmatrix}$, $C=\begin{pmatrix}2 & -2\\ 2 & 2\end{pmatrix}$ and if $BA=C^2$, find p and q.

20. $A=\begin{pmatrix}3 & 0\\ 4 & 5\end{pmatrix}$, $B=\begin{pmatrix}6 & 3\\ 8 & 5\end{pmatrix}$, $C=\begin{pmatrix}3 & 6\\ 1 & 1\end{pmatrix}$ find the matrix D, such that $CD-AB=0$.

****

Subscribe more Us YouTube/ MKS TAMIL FRIENDS

UNIT -4
GEOMETRY
TWO MARKS

Ex 4.1 Show that ΔPST~ΔPQR (i)

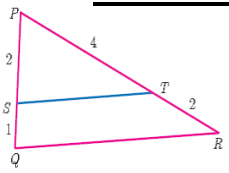

(ii)

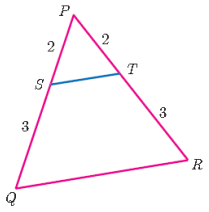

Ex 4.2

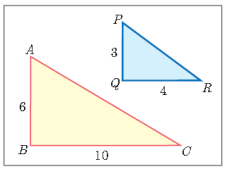

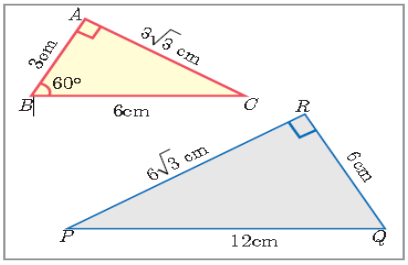

Is ΔABC ~ ΔPQR?

Ex 4.3

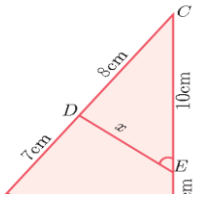

Observe the figure and find ∠*P*

Ex 4.5 In the figure ∠A=∠CED prove that ΔCAB~ΔCED. Also find the value of x.

Ex 4.6

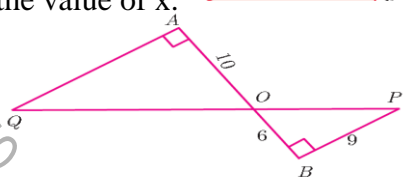

In the figure, QA and PB are perpendicular to AB.
If AO=10cm, BO=6cm and PB=9cm. Find AQ.

Ex 4.7 The perimeters of two similar triangles ABC and PQR are respectively 36 cm and 24cm . If PQ=10cm, find AB.

Ex 4.8 If ΔABC is similar to ΔDEF such that BC=3cm, EF=4cm and area of ΔABC=54cm^2. Find the area of ΔDEF.

EXERCISE 4.1

1. Check whether the which triangles are similar and find the value of x.

(i)

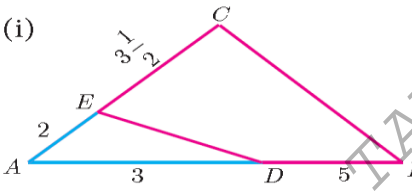

(ii)

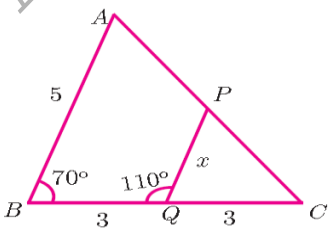

3. A vertical stick of length 6m casts a shadow 400cm long on the ground and at the same time a tower casts shadow 28m long. Using similarity, find the height of the tower.

4. Two triangles QPR and QSR, right angled at P and S respectively are drawn on the same base QR and on the same side of QR. If PR and SQ intersect at T, prove that PT × TR= ST × TQ.

5.

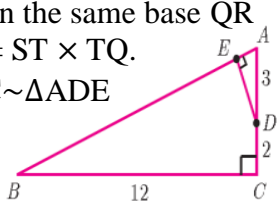

In the given figure, Δ*ABC* is right angled at C and DE ⊥ AB. Prove that ΔABC~ΔADE and hence find the lengths of AE and DE.

6.

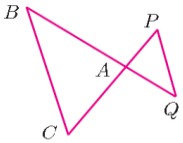

In the given figure, ΔACB~ΔAPQ. If BC=8 cm, PQ=4cm, BA=6.5cm and AP=2.8cm, find CA and AQ.

Ex 4.12 In ΔABC, if DE || BC, AD = x, DB= $x - 2$, AE = $x + 2$ and EC = $x - 1$ then find the lengths of the sides AB and AC.

Ex 4.13 D and E are respectively the points on the sides AB and AC of a ΔABC such that AB = 5.6cm, AD = 1.4cm, AC = 7.2 cm and AE = 1.8cm, show that DE || BC.

Ex 4.15

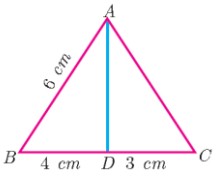

Fig. 4.39

In the given fig 4.39, AD is the bisector of ∠A.
If BD = 4cm, DC = 3cm and AB = 6cm, find AC.

Ex 4.16

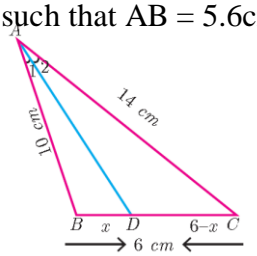

Fig. 4.40

In the given fig 4.40, AD is the bisector of ∠BAC, if AB = 10cm, AC = 14cm and BC = 6cm. Find BD and DC.

MKS TAMIL FRIENDS

Subscribe more Us YouTube/ MKS TAMIL FRIENDS

EXERCISE 4.2

1. In ΔABC, D and E are points on the sides AB and AC respectively such that DE || BC (i) If $\frac{AD}{DB} = \frac{3}{4}$ and AC = 15cm find AE.
(ii) If AD = $8x - 7$, DB = $5x - 3$, AE = $4x - 3$ and EC = $3x - 1$, find the value of x.

2. ABCD is a trapezium in which AB || DC and P, Q are points on AD and BC respectively, such that PQ || DC if PD = 18cm, BQ = 35cm and QC = 15cm, find AD.

3. In ΔABC, D and E are points on the sides AB and AC respectively. For each of the following cases show that DE || BC. (i) AB = 12cm, AD = 8cm, AE = 12cm and AC = 18cm.
(ii) AB = 5.6cm, AD = 1.4cm, AC = 7.2cm and AE = 1.8cm.

8. In ΔABC, AD is the bisector of ∠A meeting side BC at D, if AB = 10cm, AC = 14cm and BC = 6cm, find BD and DC.

9. Check whether AD is bisector of ∠A of ΔABC in each of the following (i) AB = 5cm, AC = 10cm, BD = 1.5cm and CD = 3.5cm. (ii) AB = 4cm, AC = 6cm, BD = 1.6cm and CD = 2.4cm.

EXERCISE 4.3

1. A man goes 18m due east and then 24m due north. Find the distance of his current position from the starting point?

4.

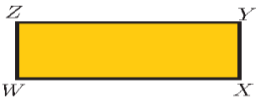

In the rectangle WXYZ, XY+YZ=17cm, and XZ+YW=26cm.
Calculate the length and breadth of the rectangle?

5. The hypotenuse of a right triangle is 6m more than twice of the shortest side. If the third side is 2m less than the hypotenuse, find the sides of the triangle.

Ex 4.24 Find the length of the tangent drawn from a point whose distance from the centre of a circle is 5cm and radius of the circle is 3cm.

Ex 4.26

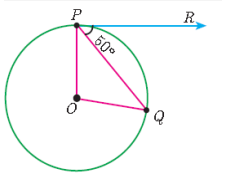

Fig. 4.64

In fig 4.64, O is the centre of a circle. PQ is a chord and the tangent PR at P makes an angle of 50° with PQ. Find ∠POQ.

Ex 4.27

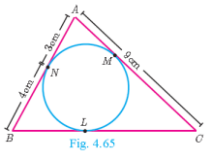

Fig. 4.65

In fig 4.65, ΔABC is circumscribing a circle. Find the length of BC.

Ex 4.28 If radii of two concentric circles are 4cm and 5cm then find the length of the chord of one circle which is a tangent to the other circle.

EXERCISE 4.4

1. The length of the tangent to a circle from a point P, which is 25cm away from the centre is 24cm. What is the radius of the circle?

2. ΔLMN is a right angled triangle with ∠L=90°. A circle is inscribed in it. The lengths of the sides containing the right angle are 6cm and 8cm. Find the radius of the circle.

4. PQ is a tangent drawn from a point P to a circle with centre O and QOR is a diameter of the circle such that ∠POR=120°. Find ∠OPQ.

5. A tangent ST to a circle touches it at B. AB is a chord such that ∠ABT = 65°.Find ∠AOB, where "O" is the centre of the circle.

7. In two concentric circles, a chord of length 16cm of larger circle becomes a tangent to the smaller circle whose radius is 6cm. find the radius of the larger circle.

8. Two circles with centres O and O′ of radii 3cm and 4cm, respectively intersect at two points P and Q, such that OP and O′P are tangents to the two circles. Find the length of the common chord PQ.

FIVE MARKS

State and prove the following theorems.

Theorem 1: Basic Proportionality Theorem (BPT) (or) Thales Theorem. (Pg No.168)
Theorem 2: Converse of Basic Proportionality Theorem (BPT) (or) Thales Theorem (Pg No.169)
Theorem 3: Angle Bisector Theorem (Pg No.170)
Theorem 4: Converse of Angle Bisector Theorem (Pg No.171)
Theorem 5: Pythagoras Theorem. (Pg No.180)

MKS TAMIL FRIENDS

Subscribe more Us YouTube/ MKS TAMIL FRIENDS

Theorem 6: Alternate Segment Theorem. (Pg No.186)
Theorem 7: State Ceva's Theorem. (Pg No.191)
Theorem 8: State Menelaus Theorem. (Pg No.192)

Ex 4.4 A boy of height 90cm is walking away from the base of a lamp post at a speed of 1.2m/sec. If the lamp post is 3.6m above the ground, find the length of his shadow cast after 4 seconds.

Ex 4.9 Two poles of height 'a' meter and 'b' meter are 'p' meter apart. Prove that the height of the point of intersection of the lines joining the top of each pole to the foot of the opposite pole is given by $\frac{ab}{a+b}$ meter.

EXERCISE 4.1

2.

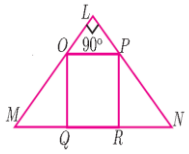

A girl looks the reflection of the top of the lamp post on the mirror which is 66m away from the foot of the lamp post. The girl whose height is 12.5m is standing 2.5m away from the mirror. Assuming the mirror is placed on the ground facing the sky and the girl, mirror and the lamppost are in a same line, find the height of the lamppost.

7. If figure OPRQ is a square and ∠MLN=90°. Prove that (i) $\Delta LOP \sim \Delta QMO$ (ii) $\Delta LOP \sim \Delta RPN$ (iii) $\Delta QMO \sim \Delta RPN$ (iv) $QR^2 = MQ \times RN$.

8. If ΔABC~ΔDEF such that area of ΔABC is $9cm^2$ and the area of ΔDEF is $16\ cm^2$ and BC=2.1cm. Find the length of EF.

9.

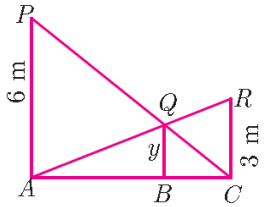

Two vertical poles of heights 6m and 3m are erected above a horizontal ground AC. Find the value of y.

Ex 4.14

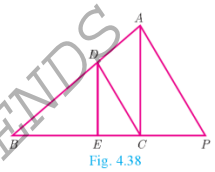

Fig. 4.38

In the given fig 4.38, DE ∥ AC and DC ∥ AP.
Prove that $\frac{BE}{EC} = \frac{BC}{CP}$.

EXERCISE 4.2

4.

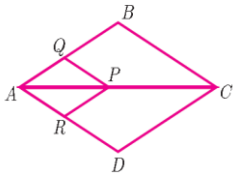

In the given fig, if PQ ∥ BC and PR ∥ CD prove that (i) $\frac{AR}{AD} = \frac{AQ}{AD}$ (ii) $\frac{QB}{AQ} = \frac{DR}{AR}$.

5. Rhombus PQRB is inscribed in ΔABC such that ∠B is one of its angle. P,Q and R lie on AB, AC and BC respectively. If AB = 12cm and BC = 6cm, find the sides PQ, RB of the rhombus.

6.

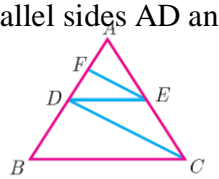

In trapezium ABCD, AB ∥ DC, E and F are points on non-parallel sides AD and BC respectively, such that EF ∥ AB. Show that $\frac{AE}{ED} = \frac{BF}{FC}$.

7. In figure DE ∥ BC and CD ∥ EF. Prove that $AD^2 = AB \times AF$.

10.

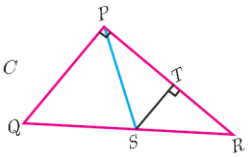

In the given figure ∠QPR=90°, PS is its bisector. If ST ⊥ PR, prove that ST × (PQ + PR) = PQ × PR.

11. ABCD is quadrilateral in which AB = AD, the bisector of ∠BAC and ∠CAD intersect the sides BC and CD at the points E and F respectively. Prove that EF ∥ BD.

Ex 4.20 An insect 8m away initially from the foot of a lamp post which is 6 m tall, crawls towards it moving through a distance. If its distance from the top of the lamp post is equal to the distance it has moved, how far is the insect away from the foot of the lamp post?

Ex 4.21 P and Q are mid-points of the sides CA and CB respectively of a ΔABC, right angled at C. Prove that $4\ (AQ^2 + BP^2) = 5AB^2$.

Ex 4.22 What length of ladder is needed to reach a height of 7 ft along the wall when the base of the ladder is 4 ft from the wall? Round off your answer to the next tenth place.

Ex 4.23 An Aeroplane leaves an airport and flies due north at a speed of 1000 km/hr. At the same time , another aeroplane leaves the same airport and flies due west at a speed of 1200 km/hr. How far apart will be the two planes after $1\frac{1}{2}$ hours?

MKS TAMIL FRIENDS

Subscribe more Us YouTube/ MKS TAMIL FRIENDS

EXERCISE 4.3

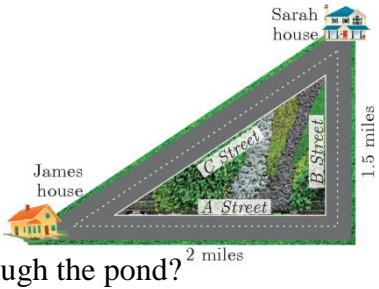

2. There are two paths that one can choose to go from Sarah's house to James house. One way is to take C street, and the other way requires to take A street and then B street. How much shorter is the direct path along C Street? (Using figure).

3. To get from point A to point B you must avoid walking through a pond. You must walk 34 m south and 41m east. To the nearest meter, how many meters would be saved if it were possible to make a way through the pond?

6. 5 m long ladder is placed leaning towards a vertical wall such that it reaches the wall at a point 4m high. If the foot of the ladder is moved 1.6m towards the wall, then find the distance by which the top of the ladder would slide upwards on the wall.

7. The perpendicular PS on the base QR of a ΔPQR intersects QR at S, such that QS = 3SR. Prove that $2PQ^2 = 2PR^2 + QR^2$.

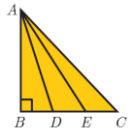

8. In the adjacent figure, ABC is a right angled triangle with right angle at B and points D, E trisect BC. Prove that $8AE^2 = 3AC^2 + 5AD^2$.

Ex 4.25 PQ is a chord of length 8cm to a circle of radius 5cm. The tangents at P and Q intersect at a point T. Find the length of the tangent TP.

Ex 4.32 Show that in a triangle, the medians are concurrent.

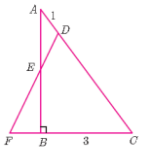

Fig. 4.73

Ex 4.33 In the given figure 4.73, ABC is a triangle with ∠B=90°,BC=3cm and AB=4cm. D is point on AC such that AD =1cm and E is the mid-point of AB. Join D and E and extend DE to meet CB at F. Find BF.

Ex 4.34 Suppose AB, AC and BC have lengths 13, 14 and 15 respectively. If $\frac{AF}{FB} = \frac{2}{5}$ and $\frac{CE}{EA} = \frac{5}{8}$. Find BD and DC.

Ex 4.35 In a garden containing several trees, three particular trees P,Q,R are located in the following way, BP=2m, CQ=3m, RA=10 m, PC=6 m, QA=5 m, RB=2 m, where A,B,C are points such that P lies on BC, Q lies on AC and R lies on AB. Check whether the trees P,Q,R lie on a same straight line.

EXERCISE 4.4

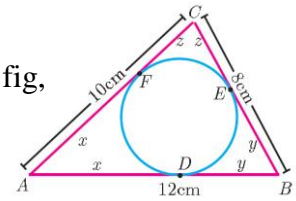

3. A circle is inscribed in ΔABC having sides 8cm, 10cm and 12cm as shown in fig, find AD, BE and CF.

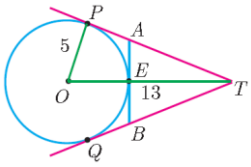

6. In the fig, O is the centre of the circle with radius 5cm. T is a point such that OT=13cm and OT intersects the circle E, if AB is the tangent to the circle at E, find the length of AB.

9. Show that the angle bisectors of a triangle are concurrent.

10. In ΔABC, with ∠B=90°, BC = 6cm and AB = 8cm, D is a point on AC such that AD = 2cm and E is the mid-point of AB. Join D to E and extend it to meet at F. find BF.

11.

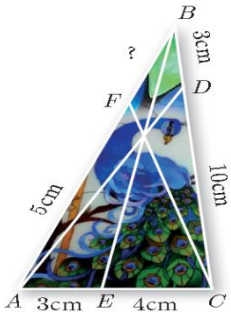

An artist has created a triangular stained glass window and has one strip of small length left before completing the window. She needs to figure out the length of left out portion based on the lengths of the other sides as shown in the figure.

UNIT EXRECISE – 4

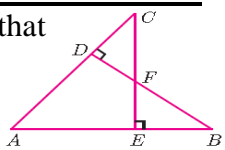

1. In the fig, if BD ⊥ AC and CE ⊥ AB, prove that
(i) ΔAEC ~ ΔADB
(ii) $\frac{CA}{AB} = \frac{CE}{DB}$

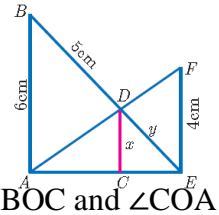

2. In the given figure AB || CD || EF. If AB = 6cm, CD = *x* cm, EF = 4cm, BD = 5cm and DE = *y* cm. Find *x* and *y*.

3. O is any point inside a triangle ABC. The bisector of ∠AOB, ∠BOC and ∠COA meet the sides AB, BC and CA in point D, E and F respectively. Show that AD × BE × CF = DB × EC × FA.

MKS TAMIL FRIENDS

Subscribe more Us YouTube/ MKS TAMIL FRIENDS

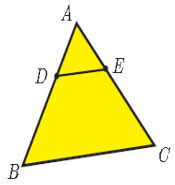

4. In the fig, ABC is a triangle in which AB = AC. Points D and E are points on the side AB and AC respectively such that AD = AE. Show that the points B, C, E and D lie on a same circle.

5. Two trains leave a railway station at the same time. The first train travels due west and the second train due north. The first train travels at a speed of 20km/hr and the second train travels at 30km/hr. after 2 hours, what is the distance between them?

6. D is the mid-point of side BC and AE ⊥ BC. If BC = a, AC = b, AB = c, ED = x, AD = p and AE = h, prove that (i) $b^2 = p^2 + ax + \frac{a^2}{4}$ (ii) $c^2 = p^2 - ax + \frac{a^2}{4}$ (iii) $b^2 + c^2 = 2p^2 + \frac{a^2}{2}$

7. A man whose eye-level is 2m above the ground wishes to find the height of a tree. He places a mirror horizontally on the ground 20m from the tree and finds that if he stands at a point C which is 4m from the mirror B, he can see the reflection of the top of the tree. How height is the tree?

8. An emu which is 8ft tall is standing at the foot of a pillar which is 30ft high. It walks away from the pillar. The shadow of the emu falls beyond emu. What is the relation between the length of the shadow and the distance from the emu to the pillar?

9. Two circles intersect at A and B. From a point P on one of the circles, lines PAC and PBD are drawn intersecting the second circle at C and D. prove that CD is parallel to the tangent at P.

10. Let ABC be a triangle and D, E, F are points on the respective sides AB, BC, AC (or their extensions). Let AD:DB = 5:3, BE:EC = 3:2 and AC = 21. Find the length of the line segment CF.

****

UNIT 5
COORDINATE GEOMETRY
TWO MARKS

Ex 5.3 If the area of the triangle formed by the vertices A(−1,2), B(k,−2) and C(7,4) (taken in order) is 22 sq.units, find the value of k.

Ex 5.8 (i) What is the slope of a line whose inclination is 30°?
(ii)What is the inclination of a line whose slope is $\sqrt{3}$?

Ex 5.9 Find the slope of a line joining the given points (i) (−6,1) and (−3,2)
(ii) $(\frac{-1}{3}, \frac{1}{2})$ and $(\frac{2}{7}, \frac{3}{7})$ (iii) (14,10) and (14,−6)

Ex 5.10 The line r passes through the points (−2,2) and (5,8) and the line s passes through the points (−8,7) and (−2,0). Is the line r perpendicular to s?

Ex 5.11 The line p passes through the points (3,−2), (12,4) and the line q passes through the points (6,−2) and (12,2). Is p parallel to q?

Ex 5.12 Show that the points (−2,5), (6,−1) and (2,2) are collinear.

EXERXISE 5.2

1. What is the slope of a line whose inclination with positive direction of x-axis is (i) 90° (ii) 0°.

2. What is the inclination of a line whose slope is (i) 0 (ii) 1 .

3. Find the slope of a line joining the points (i) $(5, \sqrt{5})$ with the origin
(ii) (sin θ, − cos θ) and (−sin θ, cos θ)

4. What is the slope of a line perpendicular to the line joining A(5,1) and P where P is the mid-point of the segment joining (4,2) and (−6,4).

5. Show that the given points are collinear. (−3,−4), (7,2) and (12,5).

6. If the three points (3,−1), (a,3), (1,−3) are collinear, find the value of a.

7. The line through the points (−2,a) and (9,3) has slope $\frac{-1}{2}$. Find the value of a.

8. The line through the points (−2,6) and (4,8) is perpendicular to the line through the points (8,12) and (x,24). Find the value of x.

9. Show that the given points form a right angled triangle and check whether they satisfies Pythagoras theorem (i) A(1,−4), B(2,−3) and C(4,−7) (ii) L(0,5), M(9,12) and N(3,14)

MKS TAMIL FRIENDS

Subscribe more Us YouTube/ MKS TAMIL FRIENDS

Ex 5.17 Find the equation of a straight line passing through (5,7) and is
(i) parallel to X axis (ii) parallel to Y axis.

Ex 5.18 Find the equation of a straight line whose (i) slope is 5 and y intercept is -9
(ii) Inclination is 45° and y intercept is 11.

Ex 5.19 Calculate the slope and y intercept of the straight line $8x-7y+6=0$

Ex 5.23 Find the equation of a straight line passing through $(5,-3)$ and $(7,-4)$.

Ex 5.25 Find the equation of a line which passes through (5,7) and makes intercepts on the axes equal in magnitude but opposite in sign.

Ex 5.26 Find the intercepts made by the line $4x-9y+36=0$ on the coordinate axes.

EXERCISE 5.3

1. Find the equation of a straight line passing through the mid-point of a line segment joining the points $(1,-5)$, $(4,2)$ and parallel to (i) X axis (ii) Y axis.

2. The equation of a straight line is $2(x-y)+5=0$. Find its slope, inclination and intercept on the Y axis.

3. Find the equation of a line whose inclination is 30° and making an intercept -3 on the Y axis.

4. Find the slope and y intercept of $\sqrt{3}x+(1-\sqrt{3})y=3$.

5. Find the value of 'a', if the line through $(-2,3)$ and $(8,5)$ is perpendicular to $y=ax+2$.

7. Find the equation of a line through the pair of points (i) $(2,\frac{2}{3})$ and $(\frac{-1}{2},-2)$ (ii) $(2,3)$ and $(-7,-1)$.

10. Find the equation of a straight line which has slope $\frac{-5}{4}$ and passing through the point $(-1,2)$.

13. Find the intercepts made by the following lines on the coordinates axes.
(i) $3x-2y-6=0$ (ii) $4x+3y+12=0$.

Ex 5.30 Find the slope of the straight line $6x+8y+7=0$

Ex 5.31 Find the slope of the line which is
(i) parallel to $3x-7y=11$ (ii) Perpendicular to $2x-3y+8=0$

Ex 5.32 Show that the straight lines $2x+3y-8=0$ and $4x+6y+18=0$ are parallel.

Ex 5.33 Show that the straight lines $x-2y+3=0$ and $6x+3y+8=0$ are perpendicular.

Ex 5.34 Find the equation of a straight line which is parallel to the line $3x-7y=12$ and passing through the point (6,4).

Ex 5.35 Find the equation of a straight line perpendicular to the line $y=\frac{4}{3}x-7$ and passing through the point $(7,-1)$.

EXERCISE 5.4

1. Find the slope of the following straight lines (i) $5y-3=0$ (ii) $7x-\frac{3}{17}=0$

2. Find the slope of the line which is
(i) Parallel to $y=0.7x-11$ (ii) Perpendicular to the line $x=-11$.

3. Check whether the given lines are parallel or perpendicular. (i) $\frac{x}{3}+\frac{y}{4}+\frac{1}{7}=0$ and $\frac{2x}{3}+\frac{y}{2}+\frac{1}{10}=0$
(ii) $5x+23y+14=0$ and $23x-5y+9=0$

4. If the straight lines $12y=-(p+3)x+12, 12x-7y=16$ are perpendicular, then find 'p'.

UNIT EXERCISE-5

4. If vertices of a quadrilateral are at $A(-5,7), B(-4,k), C(-1,-6)$ and $D(4,5)$ and its area is 72 sq. units. Find the value of k.

6. Find the equations of the lines, whose sum and product of intercepts are 1 and -6 respectively.

8. Find the image of the point (3,8) with respect to the line $x+3y=7$ assuming the line to be a plane mirror.

FIVE MARKS

Ex 5.1 Find the area of the triangle whose vertices are $(-3,5)$, $(5,6)$ and $(5,-2)$.

Ex 5.2 Show that the points $P(-1.5,3)$, $Q(6,-2)$, $R(-3,4)$ are collinear.

Ex 5.4 If the points $P(-1,-4)$, $Q(b,c)$ and $R(5,-1)$ are collinear and if $2b+c=4$, then find the values of b and c.

MKS TAMIL FRIENDS

Subscribe more Us YouTube/ MKS TAMIL FRIENDS

Ex 5.5 The floor of a hall is covered with identical titles which are in the shapes of triangles. One such triangle has the vertices at (−3,2), (−1,−1) and (1,2). If the floor of the hall is completely covered by 110 titles, find the area of the floor.

Ex 5.6 Find the area of the quadrilateral formed by the points (8,6), (5,11), (−5,12) and (−4,3).

Ex 5.7

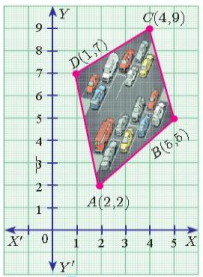

Fig. 5.14

The given diagram shows a plan for constructing a new parking lot at a campus. It is estimated that such construction would cost Rs1300 per sq. ft. What will be the total cost for making the parking lot?

EXERCISE 5.1

1. Find the area of the triangle formed by the points (i) (1,−1), (−4,6) and (−3,−5) (ii) (−10,−4), (−8,−1) and (−3,−5)

2. Determine whether the set of points are collinear? (i) $(\frac{-1}{2},3)$, (−5,6) and (−8,8) (ii) $(a, b+c)$, $(b, c+a)$ and $(c, a+b)$

3. Vertices of given triangles are taken in order and their areas are provided aside. In each case, find the value of 'p'.

S.No.	Vertices	Area (Sq. units)
(i)	(0,0), (*p*, 8), (6,2)	20
(ii)	(*p*, *p*), (5,6), (5,−2)	32

4. In each of the following, find the value of '*a*' for which the given points are collinear.
(i) (2,3), (4,*a*) and (6,−3) (ii) $(a, 2-2a)$, $(-a+1, 2a)$, and $(-4-a, 6-2a)$

5. Find the area of the quadrilateral whose vertices are at
(i) (−9,−2), (−8,−4), (2,2) and (1,−3) (ii) (−9,0), (−8,6), (−1,−2) and (−6,−3)

6. Find the value of *k*, if the area of a quadrilateral is 28 sq. units, whose vertices are (−4,−2), (−3,*k*), (3,−2) and (2,3).

7. If the points A(−3,9), B(*a, b*) and C(4,−5) are collinear and if $a+b=1$, then find *a* and *b*.

8. Let P(11,7), Q(13.5, 4) and R(9.5, 4) be the midpoints of the sides AB, BC and AC respectively of ΔABC. Find the coordinates of the vertices A, B and C. Hence find the area of ΔABC and compare this with area of ΔPQR.

9.

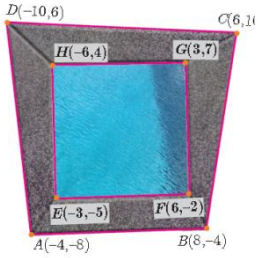

In the fig, the quadrilateral swimming pool shown is surrounded by concrete patio. Find the area of the patio.

10.

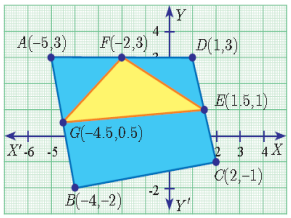

A triangular shaped glass with vertices at A(−5,− 4), B(1,6) and C(7,−4) has to be painted. If one bucket of paint covers 6 sq. ft., how many buckets of paint will be required to paint the whole glass, if only one coat of paint is applied.

11. In the figure, find the area of (i) ΔAGF (ii) ΔFED (iii) quadrilateral BCEG.

Ex 5.13 A(1,−2), B(6,−2), C(5,1) and D(2,1) be four point (i)Find the slope of the line segment (a) AB (b) CD (ii) Find the slope of the line segment (a) BC (b)AD (iii) What can you deduce from your answer.

Ex 5.14

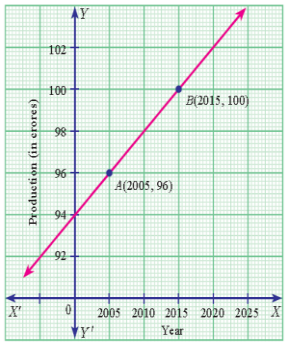

Consider the graph representing growth of population (in crores). Find the slope of the line AB and estimate the population in the year 2030?

Ex 5.15 Without using Pythagoras theorem, show that the points (1,−4), (2,−3) and (4,−7) form a right angled triangle.

Ex 5.16 Prove analytically that the line segment joining the mid-points of two sides of a triangle is parallel to the third side and is equal to half of its length.

EXERCISE 5.2

10. Show that the given points form a parallelogram A(2.5,3.5), B(10,−4), C(2.5,−2.5) and D(−5,5).

11. If the points A (2,2), B (−2,−3), C (1,−3) and D (*x, y*) form a parallelogram, then find the value of *x* and *y*.

MKS TAMIL FRIENDS

Subscribe more Us YouTube/ MKS TAMIL FRIENDS

12. Let A(3,−4), B(9,−4), C(5,−7) and D(7,−7). Show that ABCD is a trapezium.

13. A quadrilateral has vertices at A(−4,−2), B(5,−1) C(6,5) and D(−7,6). Show that the mid-points of its sides form a parallelogram.

14.

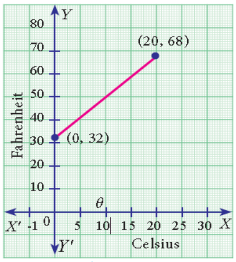

Fig. 5.31

PQRS is a rhombus. Its diagonals PR and QS intersects at the point M and satisfy QS = 2PR. If the coordinates of S and M are (1,1) and (2,−1) respectively. Find the coordinates of P.

Ex 5.20 The Graph relates temperatures y (in Fahrenheit degree) to temperature x (in Celsius degree) (a) Find the slope and y intercept (b) Write an equation of the line (c) What is the mean temperature of the earth in Fahrenheit degree if its mean temperature is 25° Celsius?

Ex 5.21 Find the equation of a line passing through the point (3,−4) and having slope $\frac{-5}{7}$.

Ex 5.22 Find the equation of a line passing through the point A(1,4) and perpendicular to the line joining points (2,5) and (4,7).

Ex 5.24 Two building of different heights are located at opposite sides of each other. If a heavy rod is attached joining the terrace of the buildings from (6,10) to (14,12), find the equation of the rod joining the buildings?

Ex 5.27 A mobile phone is put to use when the battery power is 100%. The percent of battery power 'y' (in decimal) remaining after using the mobile phone for x hours is assumed as $y = -0.25x+1$ (i)Draw a graph of the equation. (ii) Find the number of hours elapsed if the battery power is 40%. (iii)How much time does it take so that the battery has no power?

Ex 5.28 A line makes positive intercepts on coordinate axes whose sum is 7 and it passes through (−3,8). Find its equation.

Ex 5.29

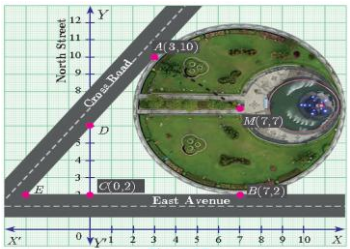

Fig. 5.37

A circular garden is bounded by East Avenue and Cross Road. Cross Road intersects North Street at D and the East Avenue at E. AD is tangential to the circular garden at A(3,10). Using the figure. (a) Find the equation of (i) East Avenue (ii) North Street (iii) Cross Road (b) Where does the Cross Road intersect the (i) East Avenue? (ii) North Street?

EXERCISE 5.3

6. The hill in the form of a right triangle has its foot at (19,3). The inclination of the hill to the ground is 45°. Find the equation of the hill joining the foot and top.

8. A cat is located at the point (−6,−4) in xy plane. A bottle of milk is kept at (5,11). The cat wish to consume the milk travelling through shortest possible distance. Find the equation of the path it needs to take its milk.

9. Find the equation of the median and altitude of ΔABC through A where the vertices are A(6,2), B(−5,−1) and C(1,9).

11. You are downloading a song. The percent y (in decimal form) of mega bytes remaining to get downloaded in x seconds is given by $y = -0.1x + 1$. (i) Graph the equation. (ii) Find the total MB of the song. (iii) After how many seconds will 75% of the song gets downloaded? (iv) After how many seconds the song will be downloaded completely?

12. Find the equation of a line whose intercepts on the x and y axes are given. (i) 4,−6 (ii) $-5,\frac{3}{4}$.

14. Find the equation of a straight line (i) Passing through (1,−4) and has intercepts which are in the ratio 2:5. (ii) Passing through (−8,4) and making equal intercepts on the coordinates axes.

Ex 5.36 Find the equation of a straight line parallel to Y axis and passing through the point of intersection of the lines $4x + 5y = 13$ and $x - 8y + 9 = 0$.

Ex 5.37 The line joining the points A(0,5) and B(4,1) is a tangent to a circle whose centre C is at the point (4,4) (i) Find the equation of the line AB (ii)Find the equation of the line through C which is perpendicular to the line AB (iii)Find the coordinates of the point of contact of tangent line AB with the circle.

MKS TAMIL FRIENDS

Subscribe more Us YouTube/ MKS TAMIL FRIENDS

EXERCISE 5.4

5. Find the equation of a straight line passing through the point $P(-5,2)$ and parallel to the line joining the points $Q(3,-2)$ and $R(-5,4)$.

6. Find the equation of a line passing through $(6,-2)$ and perpendicular to the line joining the points $(6,7)$ and $(2,-3)$.

7. $A(-3,0), B(10,-2)$ and $C(12,3)$ are the vertices of ΔABC. Find the equation of the altitude through A and B.

8. Find the equation of the perpendicular bisector of the line joining the points $A(-4,2)$ and $B(6,-4)$

9. Find the equation of a straight line through the intersection of lines $7x+3y=10, 5x-4y=1$ and parallel to the line $13x+5y+12=0$.

10. Find the equation of a straight line through the intersection of lines $5x-6y=2$, $3x+2y=10$ and perpendicular to the line $4x-7y+13=0$.

11. Find the equation of a straight line joining the point of intersection of $3x+y+2=0$ and $x-2y-4=0$ to the point of intersection of $7x-3y=-12$ and $2y=x+3$.

12. Find the equation of a straight line through the point of intersection of the lines $8x+3y=18$, $4x+5y=9$ and bisecting the line segment joining the points $(5,-4)$ and $(-7,6)$.

UNIT EXERCISE 5.

1. PQRS is a rectangle formed by joining the points $P(-1,-1), Q(-1,4), R(5,4)$ and $S(5,-1)$. A, B, C and D are mid-points of PQ, QR, RS and SP respectively. Is the quadrilateral ABCD is a square, a rectangle or a rhombus? Justify your answer.

2. The area of a triangle is 5 sq. units. Two of its vertices are (2,1) and (3,−2). The third vertex is (x,y) where $y=x+3$. Find the coordinates of the third vertex.

3. Find the area of a triangle formed by the lines $3x+y-2=0, 5x+2y-3=0$ and $2x-y-3=0$.

5. Without using distance formula, show that the points $(-2,-1)$, (4,0), (3,3) and $(-3,2)$ are vertices of a parallelogram.

7. The owner of a milk store finds that, he can sell 980 litres of milk each week at Rs.14/litre and 1220 litres of milk each week Rs16/litre. Assuming a linear relationship between selling price and demand, how many liters could he sell weekly at Rs.17/litre?

9. Find the equation of a line passing through the point of intersection of the lines $4x+7y-3=0$ and $2x-3y+1=0$ that has equal intercepts on the axes.

10. A person standing at a junction (crossing) of two straight paths represented by the equations $2x-3y+4=0$ and $3x+4y-5=0$ seek to reach the path whose equation is $6x-7y+8=0$ in the least time. Find the equation of the path that he should follow.

****

UNIT -6
TRIGONOMETRY
TWO MARKS

Ex 6.1 Prove that $\tan^2\theta - \sin^2\theta = \tan^2\theta\sin^2\theta$

Ex 6.2 Prove that $\frac{\sin A}{1+\cos A} = \frac{1-\cos A}{\sin A}$

Ex 6.3 Prove that $1+\frac{\cot^2\theta}{1+\operatorname{cosec}\theta} = \operatorname{cosec}\theta$

Ex 6.4 Prove that $\sec\theta - \cos\theta = \tan\theta\sin\theta$

Ex 6.5 Prove that $\sqrt{\frac{1+\cos\theta}{1-\cos\theta}} = \operatorname{cosec}\theta + \cot\theta$

Ex 6.6 Prove that $\frac{\sec\theta}{\sin\theta} - \frac{\sin\theta}{\cos\theta} = \cot\theta$

Subscribe more Us YouTube/ MKS TAMIL FRIENDS

EXERCISE 6.1

1. Prove the following identities.

(i) $\cot\theta + \tan\theta = \sec\theta \operatorname{cosec}\theta$ (ii) $\tan^4\theta + \tan^2\theta = \sec^4\theta - \sec^2\theta$

2. Prove the following identities

(i) $\frac{1-\tan^2\theta}{\cot^2\theta-1} = \tan^2\theta$ (ii) $\frac{\cos\theta}{1+\sin\theta} = \sec\theta - \tan\theta$

3. Prove the following identities

(i) $\sqrt{\frac{1+\sin\theta}{1-\sin\theta}} = \sec\theta + \tan\theta$ (ii) $\sqrt{\frac{1+\sin\theta}{1-\sin\theta}} + \sqrt{\frac{1-\sin\theta}{1+\sin\theta}} = 2\sec\theta$

Ex 6.18

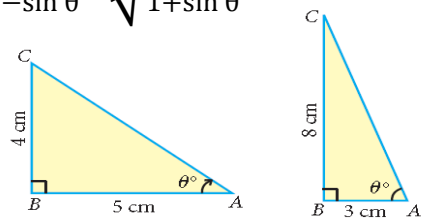

Calculate the size of ∠BAC in the given triangles.

Ex 6.19 A tower stands vertically on the ground. From a point on the ground, which is 48m away from the foot of the tower, the angle of elevation of the top of the tower is 30°. Find the height of the tower.

EXERCISE 6.2

1. Find the angle of elevation of the top of a tower from a point on the ground, which is 30 m away from the foot of a tower of height $10\sqrt{3}$m.

2. A road is flanked on either side by continuous rows of houses of height $4\sqrt{3}$m with no space in between them. A pedestrian is standing on the median of the road facing a row house. The angle of elevation from the pedestrian to the top of the house is 30°. Find the width of the road.

Ex 6.26 A player sitting on the top of a tower of height 20m observes the angle of depression of a ball lying on the ground is 60°. Find the distance between the foot of the tower and the ball.

Ex 6.27 The horizontal distance between two buildings is 140m. The angle of depression of the top of the first building when seen from the top of the second building is 30°. If the height of the first building is 60m, find the height of the second building. ($\sqrt{3} = 1.732$)

EXERCISE 6.3

1. From the top of a rock $50\sqrt{3}$ m high, the angle of depression of a car on the ground is observed to be 30°. Find the distance of the car from the rock.

2. The horizontal distance between two buildings is 70m. The angle of depression of the top of the first building when seen from the top of the second building is 45°. If the height of the second building is 120m, find the height of the first building.

FIVE MARKS

Ex 6.7 Prove that $\sin^2 A\cos^2 B + \cos^2 A\sin^2 B + \cos^2 A\cos^2 B + \sin^2 A\sin^2 B = 1$.

Ex 6.8 If $\cos\theta + \sin\theta = \sqrt{2}\sin\theta$, then prove that $\cos\theta - \sin\theta = \sqrt{2}\sin\theta$.

Ex 6.9 Prove that $(\operatorname{cosec}\theta - \sin\theta)(\sec\theta - \cos\theta)(\tan\theta + \cot\theta) = 1$

Ex 6.10 Prove that $\frac{\sin A}{1+\cos A} + \frac{\sin A}{1-\cos A} = 2\operatorname{cosec} A$

Ex 6.11 If $\operatorname{cosec}\theta + \cot\theta = P$, then prove that $\cos\theta = \frac{P^2-1}{P^2+1}$.

Ex 6.12 Prove that $\tan^2 A - \tan^2 B = \frac{\sin^2 A - \sin^2 B}{\cos^2 A\ \cos^2 B}$

Ex 6.13 Prove that $\left(\frac{\cos^3 A - \sin^3 A}{\cos A - \sin A}\right) - \left(\frac{\cos^3 A + \sin^3 A}{\cos A + \sin A}\right) = 2\sin A\cos A$.

Ex 6.14 Prove that $\frac{\sin A}{\sec A + \tan A - 1} + \frac{\cos A}{\operatorname{cosec} A + \cot A - 1} = 1$

Ex 6.15 Show that $\left(\frac{1+\tan^2 A}{1+\cot^2 A}\right) = \left(\frac{1-\tan A}{1-\cot A}\right)^2$

MKS TAMIL FRIENDS

Subscribe more Us YouTube/ MKS TAMIL FRIENDS

Ex 6.16 Prove that $\frac{(1+cot\ A+tan\ A)(sin\ A-cos\ A)}{sec^3A-cosec^3A}$ =$\sin^2 A \cos^2 A$

Ex 6.17 If $\frac{cos^2\theta}{\sin\theta}$ = p and $\frac{sin^2\theta}{\cos\theta}$ =q, then prove that $p^2q^2(p^2+q^2+3)$=1

EXERCISE 6.1

4. Prove the following identities

(i) $\sec^6\theta = tan^6\theta + 3\tan^2\theta\, sec^2\theta + 1$

(ii) $(\sin\theta + \sec\theta)^2 + (\cos\theta + \text{cosec}\,\theta)^2 = 1 + (\sec\theta + \text{cosec}\,\theta)^2$

5. Prove the following identities

(i) $\sec^4\theta(1-\sin^4\theta)-2\tan^2\theta=1$

(ii) $\frac{cot\ \theta - cos\ \theta}{\cot\theta + \cos\theta} = \frac{cosec\ \theta - 1}{\text{cosec}\ \theta + 1}$

6. Prove the following identities.

(i) $\frac{sin\ A - sin\ B}{\cos A + \cos B} + \frac{cos\ A - cos\ B}{\sin A + \sin B} = 0$

(ii) $\frac{sin^3\ A + cos^3 A}{\sin A + \cos A} + \frac{sin^3\ A - cos^3 A}{\sin A - \cos A} = 2$

7. (i) If $\sin\theta + \cos\theta = \sqrt{3}$, then prove that $\tan\theta + \cot\theta = 1$

(ii)If $\sqrt{3}\sin\theta - \cos\theta = 0$, then show that $\tan 3\theta = \frac{3\ tan\ \theta - tan^3\ \theta}{1-3\tan^2\theta}$

8. (i)If $\frac{cos\ \alpha}{\cos\beta}$ = m and $\frac{cos\ \alpha}{\sin\beta}$= n then prove that $(m^2+n^2)\ cos^2\beta = n^2$

(ii)If $\cot\theta + \tan\theta = x$ and $\sec\theta - \cos\theta = y$, then prove that $(x^2y)^{\frac{2}{3}} - (xy^2)^{\frac{2}{3}} = 1$

9. (i) if $\sin\theta + \cos\theta = p$ and $\sec\theta + cosec\ \theta = q$, then prove that $q(p^2-1)=2p$.

(ii)If $\sin\theta(1+\sin^2\theta)=\cos^2\theta$, then prove that $\cos^6\theta - 4\cos^4\theta + 8\cos^2\theta = 4$.

10. If $\frac{cos\ \theta}{1+\sin\theta} = \frac{1}{a}$, then prove that $\frac{a^2-1}{a^2+1}$ =$\sin\theta$

Ex 6.20 A kite is flying at a height of 75m above the ground. The string attached to the kite is temporarily tied to a point on the ground. The inclination of the string with the ground is 60°. Find the length of the string, assuming that there is no slack in the string.

Ex 6.21 Two ships are sailing in the sea on either sides of a lighthouse. The angle of elevation of the top of the lighthouse as observed from the ships are 30° and 45° respectively. If the lighthouse is 200m high, find the distance between the two ships. ($\sqrt{3} = 1.732$).

Ex 6.22 From a point on the ground, the angles of elevation of the bottom and top of a tower fixed at the top of a 30m high building are 45° and 60° respectively. Find the height of the tower. ($\sqrt{3} = 1.732$)

Ex 6.23 A TV tower stands vertically on a bank of a canal. The tower is watched from a point on the other bank directly opposite to it. The angle of elevation of the top of the tower is 58°. From another point 20m away from this point on the line joining this point to the foot of the tower, the angle of elevation of the top of the tower is 30°. Find the height of the tower and the width of the canal. (tan58°=1.6003)

Ex 6.24 An aeroplane sets off from G on a bearing of 24° towards H, a point 250km away. At H it changes course and heads towards J on a bearing of 55° and a distance of 180km away. (i) How far is *H* to the North of *G*? (ii) How far is *H* to the East of *G*? (iii) How far is *J* to the North of *H*? (iv) How far is *J* to the East of *H*? $\begin{pmatrix} sin24° = 0.4067 & sin11° = 0.1908 \\ cos24° = 0.9816 & cos11° = 0.9816 \end{pmatrix}$

Ex 6.25 Two trees are standing on flat ground. The angle of elevation of the top of both the trees from a point X on the ground is 40°. If the horizontal distance between X and the smaller tree is 8m and the distance of the top of the two trees is 20m, calculate (i) the distance between the point X and the top of the smaller tree.(ii) the horizontal distance between the two trees. (cos40°=0.7660)

MKS TAMIL FRIENDS

Subscribe more Us YouTube/ MKS TAMIL FRIENDS

EXERCISE 6.2

3. To a man standing outside his house, the angles of elevation of the top and bottom of a window are 60° and 45° respectively. If the height of the man is 180 cm and if he is 5 m away from the wall, what is the height of the window? ($\sqrt{3}$=1.732).

4. A statue 1.6 m tall stands on the top of a pedestal. From a point on the ground, the angle of elevation of the top of the statue is 60° and from the same point the angle of elevation of the top of the pedestal is 40°. Find the height of the pedestal. (tan 40° = 0.8391, $\sqrt{3} = 1.732$)

5.

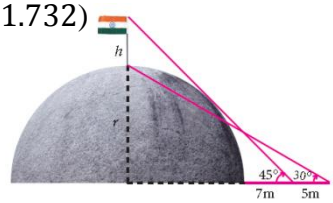

A flag pole '*h*' metre is on the top of the hemispherical dome of radius '*r*' metre. A man is standing 7m away from the dome. Seeing the top of the pole at an angle 45° and moving 5m away from the dome and seeing the bottom of the pole at an angle 30°. Find (i) the height of the pole (ii) radius of the dome. ($\sqrt{3} = 1.732$)

6. The top of a 15m high tower makes an angle of elevation of 60° with the bottom of an electronic pole and angle of elevation of 30° with the top of the pole. What is the height of the electric pole?

7. A vertical pole fixed to the ground is divided in the ratio 1:9 by a mark on it with lower part shorter than the upper part. If the two parts subtend equal angles at a place on the ground, 25m away from the base of the pole, what is the height of the pole ?

8. A traveller approaches a mountain on highway. He measures the angle of elevation to the peak at each milestone. At two consecutive milestones the angles measured are 4° and 8°. What is the height of the peak if the distance between consecutive milestones is 1mile. (tan 4°=0.0699, tan 8°=0.1405)

Ex 6.28 From the top of a tower 50m high, the angles of depression of the top and bottom of a tree are observed to be 30° and 45° respectively. Find the height of the tree. ($\sqrt{3}$= 1.732)

Ex 6.29 As observed from the top of a 60m high light house form the sea level, the angles of depression of two ships are 28° and 45°. If one ship is exactly behind the other on the same side of the lighthouse, find the distance between the two ships. (tan 28°=0.5317)

Ex 6.30 A man is watching a boat speeding away from the top of a tower. The boat makes an angle of depression of 60° with the man's eye when at a distance of 200m from the tower. After 10 seconds, the angle of depression becomes 45°. What is the approximate speed of the boat (in km/hr), assuming that it is sailing in still water? ($\sqrt{3}$= 1.732)

EXERCISE 6.3

3. From the top of the tower 60m high the angles of the depression of the top and bottom of a vertical lamp post are observed to be 38° and 60° respectively. Find the height of the lamp post. (tan 38° = 0.7813, $\sqrt{3}$ =1.732)

4. An aeroplane at an altitude of 1800m finds that two boats are sailing towards it in the same direction. The angles of depression of the boats as observed from the aeropalne are 60° and 30° respectively. Find the distance between the two boats. ($\sqrt{3}$=1.732)

5. From the top of a lighthouse, the angle of depression of two ships on the opposite sides of it are observed to be 30° and 60°. If the height of the lighthouse is h meter and the line joining the ships passes through the foot of the lighthouse, show that the distance between the ships is $\frac{4h}{\sqrt{3}}$ m.

6. A lift in a building of height 90 feet with transparent glass walls is descending from the top of the building. At the top of the building, the angle of depression to a fountain in the garden is 60°. Two minutes later, the angle of depression reduces to 30°. If the fountain is 30$\sqrt{3}$ feet from the entrance of the lift, find the speed of the lift which is descending.

Ex 6.31 From the top of a 12m high building, the angle of elevation of the top of a cable tower is 60° and the angle of depression of its foot is 30°. Determine the height of the tower.

Ex 6.32 A pole 5m high is fixed on the top of a tower. The angle of elevation of the top of the pole observed from a point 'A' on the ground is 60° and the angle of depression to the point 'A' from the top of the tower is 45°. Find the height of the tower. ($\sqrt{3}$=1.732)

MKS TAMIL FRIENDS

Subscribe more Us YouTube/ MKS TAMIL FRIENDS

Ex 6.33 From a window (h meters high above the ground) of a house in a street, the angles of elevation and depression of the top and the foot of another house on the opposite side of the street are θ_1 and θ_2 respectively. Show that the height of the opposite house is $h(1+\frac{\cot\theta_2}{\cot\theta_1})$

EXERCISE 6.4

1. From the top of the tree of height 13m the angle of elevation and depression of the top and bottom of another tree are 45° and 30° respectively. Find the height of the second tree. ($\sqrt{3}$=1.732).

2. A man is standing on the deck of a ship, which is 40m above water level. He observes the angle of elevation of the top of a hill as 60° and the angle of depression of the base of the hill as 30°. Calculate the distance of the hill from the ship and the height of the hill. ($\sqrt{3}$=1.732).

3. If the angle of elevation of a cloud from appoint 'h' meter above a lake is θ_1 and the angle of depression of its reflection in the lake is θ_2. Prove that the height that the cloud is located from the ground is $\frac{h(\tan\theta_1+\tan\theta_2)}{\tan\theta_2-\tan\theta_1}$.

4. The angle of elevation of the top of a cell phone tower from the foot of a high apartment is 60° and the angle of depression of the foot of the tower from the top of the apartment is 30°. If the height of the apartment is 50m, find the height of the cell phone tower. According to radiations control norms, the minimum height of a cell phone tower should be 120m. State if the height of the above mentioned cell phone tower meets the radiation norms.

5. The angles of elevation and depression of the top and bottom of a lamp post from the top of a 66m high apartment are 60° and 30° respectively. Find (i)The height of the lamp post. (ii)The difference between height of the lamp post and the apartment. (iii)The distance between the lamp post and the apartment. ($\sqrt{3}$ =1.732)

6.

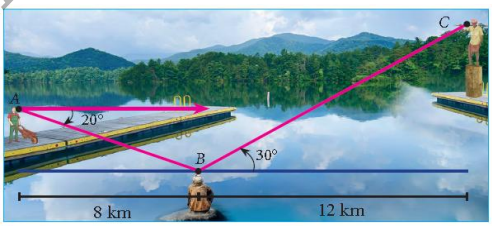

Three villagers A,B and C can see each other across a valley. The horizontal distance between A and B is 8km and the horizontal distance between B and C is 12km. The angle of depression of B from A is 20° and the angle of elevation of C from B is 30°. Calculate : (i) The vertical height between A and B (ii) The vertical height between B and C. (tan 20°=0.3640, $\sqrt{3}$=1.732)

UNIT EXERCISE -6

1. Prove that (i) $\cot^2 A\left(\frac{\sec A-1}{1+\sin A}\right)+\sec^2 A\left(\frac{\sin A-1}{1+\sec A}\right)=0$ (ii) $\frac{\tan^2\theta-1}{\tan^2\theta+1}=1-2\cos^2\theta$

2. Prove that $\left(\frac{1+\sin\theta-\cos\theta}{1+\sin\theta+\cos\theta}\right)=\frac{1-\cos\theta}{1+\cos\theta}$

3. If $x\sin^3\theta+y\cos^3\theta=\sin\theta\cos\theta$ *and* $x\sin\theta=y\cos\theta$, then prove that $x^2+y^2=1$.

4. If $a\cos\theta-b\sin\theta=c$, then prove that $(a\sin\theta+b\cos\theta)=\pm\sqrt{a^2+b^2-c^2}$

5. A bird is sitting on the top of a 80m high tree. From a point on the ground, the angle of elevation of the bird is 45°. The bird flies away horizontally in such a way that it remained at a constant height from the ground. After 2 seconds, the angle of elevation of the bird from the same point is 30°. Determine the speed at which the bird flies.($\sqrt{3}=1.732$)

6. An aeroplane is flying parallel to the Earth's surface at a speed of 175m/sec and at a height of 600m. The angle of elevation of the aeroplane from a point on the Earth's surface is 37°at a given point. After what period of time does the angle of elevation increase to 53°?
($\tan 53°=1.3270, \tan 37°=0.7536$)

7. A bird is flying from A towards B at an angle of 35°, a point 30km away from A. At B it changes its course of flight and heads towards C on a bearing of 48° and distance 32km away.
(i) How far is B to the North of A? (ii) How far is B to the West of A?
(iii) How far is C to the North of B? (iv) How far is C to the East of B?
(sin 55° = 0.8192, cos 55° = 0.5736, sin 42° = 0.6691, cos 42° = 0.7431)

MKS TAMIL FRIENDS

Subscribe more Us YouTube/ MKS TAMIL FRIENDS

8. Two ships are sailing in the sea on either side of the lighthouse. The angles of depression of two ships as observed from the top of the lighthouse are 60° and 45° respectively. If the distance between the ships is $200\left(\frac{\sqrt{3}+1}{\sqrt{3}}\right)$ meter, find the height of the lighthouse.

9. A building and a statue are in opposite side of a street from each other 35m apart. From a point on the roof of building the angle of elevation of the top of statue is 24° and the angle of depression of base of the statue is 34°. Find the height of the statue. (tan 24° = 0.4452, tan 34° = 0.6745).

****

UNIT 7 – MENSURATION

TWO MARKS

Ex 7.1 A cylindrical drum has a height of 20cm and base radius of 14cm. Find its curved surface area and the total surface area.

Ex 7.2 The curved surface area of a right circular cylinder of height 14cm is 88cm^2. Find the diameter of the cylinder.

Ex 7.3 A garden roller whose length is 3m long and whose diameter is 2.8m is rolled to level a garden. How much area will it cover in 8 revolutions?

Ex 7.4 If one litre of paint covers 10 m^2, how many litres of paint is required to paint the internal and external surface areas of a cylindrical tunnel whose thickness is 2m, internal radius is 6m and height is 25m.

Ex 7.5 The radius of a conical tent is 7m and the height is 24m. Calculate the length of the canvas used to make the tent if the width of the rectangular canvas is 4m?

Ex 7.6 If the total surface area of a cone of radius 7cm is 704cm^2, then find its slant height.

Ex 7.8 Find the diameter of a sphere whose surface area is 154m^2.

Ex 7.9 The radius of a spherical balloon increases from 12cm to 16cm as air being pumped into it. Find the ratio of the surface area of the balloons in the two cases.

Ex 7.10 If the base area of a hemispherical solid is 1386m^2, then find its total surface area?

Ex 7.12

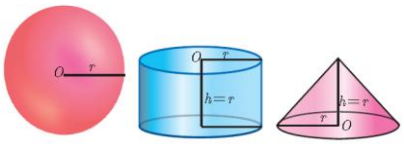

A sphere , a cylinder and a cone in the following figure are of the same radius, where as cone and cylinder are of same height. Find the ratio of their curved surface areas.

Ex 7.13 The slant height of a frustum of a cone is 5cm and the radii of its ends are 4cm and 1cm. Find its curved surface area.

MKS TAMIL FRIENDS

EXERCISE 7.1

1. The radius and height of a cylinder are in the ratio 5:7 and its curved surface area is 5500 sq. cm. Find its radius and height.

2. A solid iron cylinder has total surface area of 1848 sq. m. Its curved surface area is five-sixth of its total surface area. Find the radius and height of the iron cylinder.

3. The external radius and the length of a hollow wooden log are 16cm and 13cm respectively. If its thickness is 4cm then find its T.S.A.

5. 4 persons live in a conical tent whose slant height is 19cm. If each person require 22cm^2 of the floor area, then find the height of the tent.

7. The ratio of the radii of two right circular cones of same height is 1:3. Find the ratio of their curved surface area when the height of each cone is 3 times the radius of the smaller cone.

8. The radius of a sphere increases by 25%. Find the percentage increase in its surface area.

Ex 7.15 Find the volume of a cylinder whose height is 2m and whose base area is 250m^2.

Ex 7.19 The volume of a solid right circular cone is 11088 cm^3. If its height is 24cm, then find the radius of the cone.

Ex 7.20 The ratio of the volumes of two cones is 2:3. Find the ratio of the radii if the height of second cone is double the height of the first.

Subscribe more Us YouTube/ MKS TAMIL FRIENDS

EXERCISE 7.2

1. A 14m deep well with inner diameter 10m is dug and the earth taken out is evenly spread all around the well to form an embankment of width 5m. Find the height of the embankment.

Ex 7.29 A metallic sphere of radius 16cm is melted and recast into small spheres each of radius 2cm. how many small spheres can be obtained?

Ex 7.30 A cone of height 24cm is made up of modelling clay. A child reshapes it in the form of a cylinder of same radius as cone. Find the height of the cylinder.

EXERCISE 7.4

1. An aluminium sphere of radius 12cm is melted to make a cylinder of radius 8cm. find the height of the cylinder.

2. Water is flowing at the rate of 15km per hour through a pipe of diameter 14cm into a rectangular tank which is 50m long and 44m wide. Find the time in which the level of water in the tanks will rise by 21cm.

3. A conical flask is full of water. The flask has base radius *r* units and height *h* units, the water poured into a cylindrical flask of base radius *r* units. Find the height of water in the cylindrical flask.

UNIT EXERCISE -7

1. The barrel of a fountain-pen cylindrical in shape, is 7cm long and 5mm in diameter. A full barrel of ink in the pen will be used for writing 330 words on an average. How many words can be written using a bottle of ink containing one fifth of a litre?

2. A hemispherical tank of radius 1.75m is full of water. It is connected with a pipe which empties the tank at the rate of 7 litre per second. How much time will it take to empty the tank completely?

3. Find the maximum volume of a cone that can be carved out of a solid hemisphere of radius *r* units.

FIVE MARKS

Ex 7.7

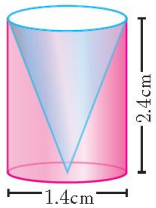

From a solid cylinder whose height is 2.4cm and diameter 1.4cm, a conical cavity of the same height and base is hollowed out in the given figure. Find the total surface area of the remaining solid.

Ex 7.11 The internal and external radii of a hollow hemispherical shell are 3m and 5m respectively. Find the T.S.A and C.S.A of the shell.

Ex 7.14 An industrial metallic bucket is in the shape of the frustum of a right circular cone whose top and bottom diameters are 10m and 4 m whose height is 4m. Find the curved and total surface area of the bucket.

EXERCISE 7.1

4. A right angled triangle PQR where ∠Q=90° is rotated about QR and PQ. If QR=16cm and PR=20cm, compare the curved surface areas of the right circular cones so formed by the triangle.

6. A girl wishes to prepare birthday caps in the form of right circular cones for her birthday party, using a sheet of paper whose area is 5720 cm^2, how many caps can be made with radius 5cm and height 12cm.

9.

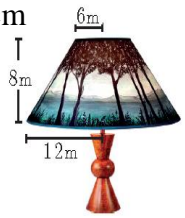

The internal and external diameters of a hollow hemispherical vessel are 20cm and 28cm respectively. Find the cost to paint the vessel all over at Rs.0.14 per cm^2.

10. The frustum shaped outer portion of the table lamp has to be painted including the top part. Find the total cost of painting the lamp if the cost of painting 1 sq. cm is Rs.2.

Ex 7.16 The volume of a cylindrical water tank is 1.078×10^6 litre. If the diameter of the tank is 7m, find its height.

Ex 7.17 Find the volume of the iron used to make a hollow cylinder of height 9cm and whose internal and external radii are 21cm and 28cm respectively.

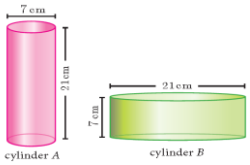

Ex 7.18 For the cylinders A and B in the given fig, (i)Find out the cylinder whose volume is greater. (ii)Verify whether the cylinder with greater volume has greater total surface area. (iii)Find the ratios of the volumes of the cylinders A and B.

Ex 7.21 The volume of a solid hemisphere is 29106 cm^3. Another hemisphere whose volume is two-third of the above is carved out. Find the radius of the new hemisphere.

MKS TAMIL FRIENDS

Subscribe more Us YouTube/ MKS TAMIL FRIENDS

Ex 7.22 Calculate the weight of a hollow brass sphere if the inner diameter is 14cm and thickness is 1mm, and whose density is 17.3 g/cm^3.

Ex 7.23 If the radii of the circular ends of a frustum which is 45cm high are 28cm and 7cm, find the volume of the frustum.

EXERCISE 7.2

2. A cylindrical glass with diameter 20cm has water to a height of 9cm. A small cylindrical metal of radius 5cm and height 4cm is immersed it completely. Calculate the raise of the water in the glass?

3. If the circumference of a conical wooden piece is 484cm then find its volume when its height is 105cm.

4. A conical container is fully filled with petrol. The radius is 10m and the height is 15m. If the container can release the petrol through its bottom at the rate of 25 cu.m. per minute, in how many minutes the container will be emptied. Round off your answer to the nearest minute.

5. A right angled triangle whose sides are 6cm, 8cm and 10cm is revolved about the sides containing the right angle in two ways. Find the difference in volumes of the two solids so formed.

6. The volumes of two cones of same base radius are 3600 cm^3 and 5040 cm^3. Find the ratio of heights.

7. If the ratio of radii of two spheres is 4:7, find the ratio of their volumes.

8. A solid sphere and a solid hemisphere have equal total surface area. Prove that the ratio of their volume is $3\sqrt{3}$:4.

9. The outer and inner surface areas of a spherical copper shell are 576π cm^2 and 324π cm^2 respectively. Find the volume of the material required to make the shell.

10. A container open at the top is in the form of a frustum of a cone of height 16cm with radii of its lower and upper ends are 8cm and 20cm respectively. Find the cost of milk which can completely fill a container at the rate of Rs40 per litre.

Ex 7.24

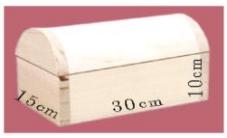

A toy is in the shape of a cylinder surmounted by a hemisphere. The height of the toy is 25cm. find the total surface area of the toy if its common diameter is 12cm.

Ex 7.25 A jewel box in the given figure is in the shape of a cuboid of dimensions 30cm × 15 cm × 10cm surmounted by a half part of a cylinder as shown in the figure. Find the volume and T.S.A. of the box.

Ex 7.26 Arul has to make arrangements for the accommodation of 150 persons for his family function. For this purpose, he plans to build a tent which is in the shape of cylinder surmounted by a cone. Each person occupies 4 sq. m of the space on ground and 40 cu.m. of air to breathe. What should be the height of the conical part of the tent if the height of cylindrical part is 8m?

Ex 7.27 A funnel consists of a frustum of a cone attached to a cylindrical portion 12cm long attached at the bottom. If the total height be 20cm, diameter of the cylindrical portion be 12cm and the diameter of the top of the funnel be 24cm. find the outer surface area of the funnel.

Ex 7.28

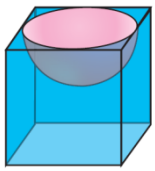

A hemispherical section is cut out from one face of a cubical block in the given figure such that the diameter l of the hemisphere is equal to side length of the cube. Determine the surface area of the remaining solid.

EXERCISE 7.3

1. A vessel is in the form of a hemispherical bowl mounted by a hollow cylinder. The diameter is 14cm and the height of the vessel is 13 cm. Find the capacity of the vessel.

2. Nathan an engineering student was asked to make a model shaped like a cylinder with two cones attached at its two ends. The diameter of the model is 3cm and its length is 12cm. If each cone has a height of 2cm, find the volume of the model that Nathan made.

3. From a solid cylinder whose height is 2.4 cm and the diameter 1.4cm, a cone of the same height and same diameter is carved out. Find the volume of the remaining solid to the nearest cm^3.

4.

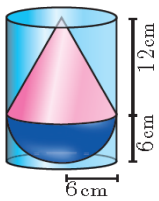

A solid consisting of a right circular cone of height 12 cm and radius 6 cm standing on a hemisphere of radius 6 cm is placed upright in a right circular cylinder full of water such that it touches the bottom. Find the volume of the water displaced out of the cylinder, if the radius of the cylinder is 6cm and height is 18cm.

MKS TAMIL FRIENDS

Subscribe more Us YouTube/ MKS TAMIL FRIENDS

5. A capsule is in the shape of a cylinder with two hemisphere stuck to each of its ends. If the length of entire capsule is 12mm and the diameter of the capsule is 3mm, how much medicine it can hold?

6.

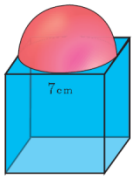

As shown in the figure a cubical block of side 7cm is surmounted by a hemisphere. Find the surface area of the solid.

7. A right circular cylinder just enclose a sphere of radius r units. Calculate
(i) the surface area of the sphere. (ii) the curved surface area of the cylinder.
(iii) the ratio of the areas obtained in (i) and (ii).

8. A shuttle cock used for playing badminton has the shape of a frustum of a cone is mounted on a hemisphere. The diameters of the frustum are 5cm and 2cm. the height of the entire shuttle cock is 7cm. find its external surface area.

Ex 7.31 A right circular cylindrical container of base radius 6cm and height 15 cm is full of ice cream. The ice cream is to be filled in cones of height 9cm and base radius 3cm,having a hemispherical cap. Find the number of cones needed to empty the container.

EXERCISE 7.4

4. A solid right circular cone of diameter 14cm and height 8cm is melted to form a hollow sphere. If the external diameter of the sphere is 10cm, find the internal diameter.

5. Seenu's house has an overhead tank in the shape of a cylinder. This is filled by pumping water from a sump (underground tank) which is in the shape of a cuboid. The sump has dimensions 2m × 1.5m×1m. The overhead tank has its radius of 60cm and height 105cm. Find the volume of the water left in the sump after the overhead tank has been completely filled with water from the sump which has been full, initially.

6. The internal and external diameter of a hollow hemispherical shell are 6cm and 10cm respectively. If it is melted and recast into a solid cylinder of diameter 14cm, then find the height of the cylinder.

7. A solid sphere of radius 6cm is melted into a hollow cylinder of uniform thickness. If the external radius of the base of the cylinder is 5cm and its height is 32cm, then find the thickness of the cylinder.

8. A hemispherical bowl is filled to the brim with juice. The juice is poured into a cylindrical vessel whose radius is 50% more than its height. If the diameter is same for both the bowl and the cylinder then find the percentage of juice that can be transferred from the bowl into the cylindrical vessel.

UNIT EXERCISE -7

4. An oil funnel of tin sheet consists of a cylindrical portion 10cm long attached to a frustum of a cone. If the total height is 22cm, the diameter of the cylindrical portion be 8cm and the diameter of the top of the funnel be 18cm, then find the area of the tin sheet required to make the funnel.

5. Find the number of coins, 1.5cm in diameter and 2mm thick, to be melted to form a right circular cylinder of height 10cm and diameter 4.5cm.

6. A hollow metallic cylinder whose external radius is 4.3cm and internal radius is 1.1cm and whole length is 4cm is melted and recast into a solid cylinder of 12cm long. Find the diameter of solid cylinder.

7. The slant height of a frustum of a cone is 4m and the perimeter of circular ends are 18m and 16m. find the cost of painting its curved surface area at Rs100 per sq. m.

8. A hemispherical hollow bowl has material of volume $\frac{436\pi}{3} cm^3$. Its external diameter is 14cm. Find its thickness.

9. The volume of a cone is $1005\frac{5}{7} cm^3$. The area of its base is $201\frac{1}{7} cm^2$. Find the slant height of the cone.

10. A metallic sheet in the form of a sector of a circle of radius 21cm has central angle of 216°. The sector is made into a cone by bringing the bounding radii together. Find the volume of the cone formed.

****

MKS TAMIL FRIENDS

Subscribe more Us YouTube/ MKS TAMIL FRIENDS

UNIT -8
STATISTICS AND PROBABILITY
TWO MARKS

Ex 8.1 Find the range and coefficient of range of the following data: 25,67,48,53,18,39,44.

Ex 8.2 Find the range of the following distribution.

Age (in years)	16-18	18-20	20-22	22-24	24-26	26-28
Number of students	0	4	6	8	2	2

Ex 8.3 The range of a set of data is 13.67 and the largest value is 70.08. Find the smallest value.

EXERCISE 8.1

1. Find the range and coefficient of range of the following data.
(i) 63, 89, 98, 125, 79, 108, 117, 68 (ii) 43.5, 13.6, 18.9, 38.4, 61.4, 29.8

2. If the range and the smallest value of a set of data are 36.8 and 13.4 respectively, then find the largest value.

3. Calculate the range of the following data.

Income	400-450	450-500	500-550	550-600	600-650
Number of workers	8	12	30	21	6

7. Find the standard deviation of first 21 natural numbers.

8. If the standard deviation of a data is 4.5 and if each value of the data is decreased by 5, then find the new standard deviation.

9. If the standard deviation of a data is 3.6 and each value of the data is divided by 3, then find the new variance and new standard deviation.

Ex 8.15 The mean of a data is 25.6 and its coefficient of variation is 18.75. Find the standard Deviation.

Ex 8.16 The following table gives the values of mean and variance of heights and weights of the 10th standard students of a school. Which is more varying than the other?

	Height	Weight
Mean	155 cm	46.50 kg
Variance	72.25 cm^2	28.09 kg^2

EXERCISE 8.2

1. The standard deviation and mean of a data are 6.5 and 12.5 respectively. Find the coefficient of variation.

2. The standard deviation and coefficient of variation of a data are 1.2 and 25.6 respectively. Find the value of mean.

3. If the mean and coefficient of variation of a data are 15 and 48 respectively, then find the value of standard deviation.

4. If $n = 5, \overline{x} = 6, \Sigma x^2 = 765$, then calculate the coefficient of variation.

Ex 8.21 Two coins are tossed together. What is the probability of getting different faces on the coins?

Ex 8.23 What is the probability that a leap year selected at random will contain 53 Saturdays (Hint: 366=52×7+2)

Ex 8.24 A die is rolled and a coin is tossed simultaneously. Find the probability that the die shows an odd number and the coin shows a head.

EXERCISE 8.3

1. Write the sample space for tossing three coins using tree diagram.

2. Write the sample space for selecting two balls from a bag containing 6 balls numbered 1 to 6 (using tree diagram).

3. If A is an event of a random experiment such that P(A) : P($\overline{A}$) = 17:15 and $n(S)$ = 640, then find (i) P($\overline{A}$) (ii) n (A).

4. A coin is tossed thrice. What is the probability of getting two consecutive tails?

MKS TAMIL FRIENDS

Subscribe more Us YouTube/ MKS TAMIL FRIENDS

Ex 8.27 If P(A)=0.37, P(B)=0.42, P(A∩B)=0.09, then find P(AUB).

Ex 8.28 What is the probability of drawing either a king or a queen in a single draw from a well shuffled pack of 52 cards?

EXERCISE 8.4

1. If P (A) = $\frac{2}{3}$, P(B) = $\frac{2}{5}$, P(AUB) = $\frac{1}{3}$, then find P(A∩B).

2. A and B are two events such that, P(A) = 0.42, P(B) = 0.48 and P(A∩B) = 0.16. Find (i) P (not A) (ii) P(not B) (iii) P(A or B).

3. If A and B are two mutually exclusive events of a random experiment and P (not A) = 0.45, P(AUB) = 0.65, then find P(B).

FIVE MARKS

Ex 8.4 The number of televisions sold in each day of a week are 13, 8, 4, 9, 7, 12, 10. Find its standard deviation.

Ex 8.5 The amount of rainfall in a particular season for 6 days are given as 17.8 cm, 19.2cm, 16.3cm, 12.5cm, 12.8cm and 11.4cm. Find its standard deviation.

Ex 8.6 The marks scored by 10 students in a class test are 25, 29, 30, 33, 35, 37, 38, 40, 44, 48. Find the standard deviation.

Ex 8.7 The amount that the children have spent for purchasing some eatables in one day trip of a school are 5, 10, 15, 20, 25, 30, 35, 40. Using step deviation method, find the standard deviation of the amount they have spent.

Ex 8.8 Find the standard deviation of the following data 7, 4, 8, 10, 11. Add 3 to all the values then find the standard deviation for the new values.

Ex 8.9 Find the standard deviation of the data 2, 3, 5, 7, 8. Multiply each data by 4. Find the standard deviation of the new values.

Ex 8.10 Find the mean and variance of the first n natural numbers.

Ex 8.11 48 students were asked to write the total number of hours per week they spent on watching television. With this information find the standard deviation of hours spent for watching television.

x	6	7	8	9	10	11	12
f	3	6	9	13	8	5	4

Ex 8.12 The marks scored by the students in a slip test are given below. Find the standard deviation of their marks.

x	4	6	8	10	12
f	7	3	5	9	5

Ex 8.13 Marks of the students in a particular subject of a class are given below. Find its SD.

Marks	0-10	10-20	20-30	30-40	40-50	50-60	60-70
Number of students	8	12	17	14	9	7	4

Ex 8.14 The mean and standard deviation of 15 observations are found to be 10 and 5 respectively. On rechecking it was found that one of the observation with value 8 was incorrect. Calculate the correct mean and standard deviation if the correct observation value was 23?

EXERCISE 8.1

4. A teacher asked the students to complete 60 pages of a record note book. Eight students have completed only 32, 35, 37, 30, 33, 36, 35 and 37 pages. Find the standard deviation of the pages yet to be completed by them.

5. Find the variance and standard deviation of the wages of 9 workers given below: Rs.310, Rs.290, Rs.320, Rs.280, Rs.300, Rs.290, Rs.320, Rs.310, Rs.280.

6. A wall clock strikes the bell once at 1 o'clock, 2 times at 2 o'clock, 3 times at 3 o'clock and so on. How many times will it strike in a particular day. Find the standard deviation of the number of strikes the bell make a day.

10. The rainfall recorded in various places of five districts in a week are given below. Find its SD.

Rainfall (in mm)	45	50	55	60	65	70
Number of places	5	13	4	9	5	4

MKS TAMIL FRIENDS

Subscribe more Us YouTube/ MKS TAMIL FRIENDS

11. In a study about viral fever, the number of people affected in a town was noted as. Find its SD.

Age in years	0-10	10-20	20-30	30-40	40-50	50-60	60-70
Number of people affected	3	5	16	18	12	7	4

12. The measurement of the diameters (in cm) of the plates prepared in a factory is given below. Find its standard deviation.

Diameter(cm)	21-24	25-28	29-32	33-36	37-40	41-44
Number of plates	15	18	20	16	8	7

13. The time taken by 50 students to complete a 100 meter race is given below. Find its SD.

Time taken(sec)	8.5-9.5	9.5-10.5	10.5-11.5	11.5-12.5	12.5-13.5
Number of students	6	8	17	10	9

14. For a group of 100 candidates the mean and standard deviation of their marks were found to be 60 and 15 respectively. Later on it was found that the scores 45 and 72 were wrongly entered as 40 and 27. Find the correct mean and standard deviation.

15. The mean and variance of seven observations are 8 and 16 respectively. If five of these are 2, 4, 10, 12 and 14, then find the remaining two observations.

Ex 8.17 The consumption of number of guava and orange on a particular week by a family are given below. Which fruit is consistently consumed by the family?

Number of Guavas	3	5	6	4	3	5	4
Number of Oranges	1	3	7	9	2	6	2

EXERCISE 8.2

5. Find the coefficient of variation of 24, 26, 33, 37, 29, 31.

6. The time taken (in minute) to complete a homework by 8 students in a day are given by 38, 40,47, 44, 46, 43, 49, 53. Find the coefficient of variation.

7. The total marks scored by two students Sathya and Vidhya in 5 subjects are 460 and 480 with standard deviation 4.6 and 2.4 respectively. Who is more consistent in performance?

8. The mean and standard deviation of marks obtained by 40 students of a class in three subjects Mathematics, Science and Social science are given. Which of the three subjects shows highest variation and which shows lowest variation in marks?

Subject	Mean	SD
Mathematics	56	12
Science	65	14
Social Science	60	10

9. The temperature of two cities A and B in a winter season are given below. Find which city is more consistent in temperature changes?

Temperature of city A (in degree Celsius)	18	20	22	24	26
Temperature of city B (in degree Celsius)	11	14	15	17	18

Ex 8.18 Express the sample space for rolling two dice using tree diagram.

Ex 8.19 A bag contains 5 blue balls and 4 green balls. A ball is drawn at random from the bag. Find the probability that the ball drawn is (i) blue (ii) not blue.

Ex 8.20 Two dice are rolled. Find the probability that the sum of outcomes is (i) equal to 4 (ii) greater than 10 (iii) less than 13.

Ex 8.22 From a well shuffled pack of 52 cards, one card is drawn at random. Find the probability of getting (i) red card (ii) heart card (iii) red king (iv) face card (v) number card.

Ex 8.25 A bag contains 6 green balls, some black and red balls. Number of black balls is as twice as the number of red balls. Probability of getting a green ball is thrice the probability of getting a red ball. Find (i) number of black balls (ii) total number of balls.

Ex 8.26 A game of chance consists of spinning an arrow which is equally likely to come to rest pointing to one of the numbers 1,2,3,…,12. What is the probability that it will point to (i) 7 (ii) a prime number (iii) a composite number?

MKS TAMIL FRIENDS

Subscribe more Us YouTube/ MKS TAMIL FRIENDS

EXERCISE 8.3

5. At a fete, cards bearing numbers 1 to 1000, one number on one card are put in a box. Each player selects one card at random and that card is not replaced. If the selected card has a perfect square number greater than 500, the player wins a prize. What is the probability that (i) the first player wins a prize (ii) the second player wins a prize, if the first has won?

6. A bag contains 12 blue balls and x red balls. If one ball is drawn at random (i) what is the probability that it will be a red ball? (ii) If 8 more red balls are put in the bag, and if the probability of drawing a red ball will be twice that of the probability in (i), then find x.

7. Two unbiased dice are rolled once. Find the probability of getting (i) the doublet (equal numbers on both dice) (ii) the product as a prime number (iii) the sum as a prime number (iv) the sum as 1.

8. Three fair coins are tossed together. Find the probability of getting (i) all heads (ii) at least one tail (iii) at most one head (iii) at most two tails.

9. Two dice are numbered 1, 2, 3, 4, 5, 6 and 1, 1, 2, 2, 3, 3 respectively. They are rolled and the sum of the numbers on them is noted. Find the probability of getting each sum from 2 to 9 separately.

10. A bag contains 5 red balls, 6 white balls, 7 green balls, 8 blackballs. One ball is drawn at random from the bag. Find the probability that the ball drawn is (i) white (ii) black or red (iii) not white (iv) neither white nor black.

11. In a box there are 20 non-defective and some defective bulbs. If the probability that a bulb selected at random from the box found to be defective is $\frac{3}{8}$ then, find the number of defective bulbs.

12. The king and queen of diamonds, queen and jack of hearts, jack and king of spades are removed from a deck of 52 playing cards and then well shuffled. Now one card is drawn at random from the remaining cards. Determine the probability that the card is (i) a clavor (ii) a queen of red card (iii) a king of black card.

13.

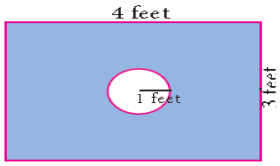

Some boys are playing a game, in which the stone thrown by them landing in a circular region (given in the figure) is considered as win and landing other than the circular region is considered as loss. What is the probability to win the game?

14. Two customers Priya and Amuthan are visiting a particular shop in the same week (Monday to Saturday). Each is equally likely to visit the shop on anyone day as on another day. What is the probability that both will visit the shop on (i) the same day (ii) different days (iii) consecutive days?

15. In a game, the entry fee is Rs.150. The game consists of tossing a coin 3 times. Dhana bought a ticket for entry. If one or two heads show, she gets her entry fee back. If she throws 3 heads, she receives double the entry fees. Otherwise she will lose. Find the probability that she (i) gets double entry fee (ii) just gets her entry fee (iii) loses the entry fee.

Theorem 1: If A and B are two events associated with a random experiment, then prove that

(i) $P(A \cap \overline{B}) = P(\text{only } A) = P(A) - P(A \cap B)$ (ii) $P(\overline{A} \cap B) = P(\text{only } B) = P(B) - P(A \cap B)$

Theorem 2: State and prove Addition Theorem of Probability.

Ex 8.29 Two dice are rolled together. Find the probability of getting a doublet or sum of faces as 4.

Ex 8.30 If A and B are two events such that P(A)= $\frac{1}{4}$, P(B)= $\frac{1}{2}$ and P(A and B) = $\frac{1}{8}$, find (i) P(A or B) (ii) P(not A and not B).

Ex 8.31 A card is drawn from a pack of 52 cards. Find the probability of getting a king or a heart or a red card.

Ex 8.32 In a class of 50 students, 28 opted for NCC, 30 opted for NSS and 18 opted both NCC and NSS. One of the students is selected at a random. Find the probability that (i) The student opted for NCC but not NSS. (ii)The student opted for NSS but not NCC. (iii)The student opted for exactly one of them.

Ex 8.33 A and B are two candidates seeking admission to IIT. The probability that A getting selected is 0.5 and the probability that both A and B getting selected is 0.3. Prove that the probability of B being selected is at most 0.8.

MKS TAMIL FRIENDS

Subscribe more Us YouTube/ MKS TAMIL FRIENDS

EXERCISE 8.4

4. The probability that at least one of A and B occur is 0.6. If A and B occur simultaneously with probability 0.2, then find $P(\overline{A}) + P(\overline{B})$.

5. The probability of happening of an event A is 0.5 and that of B is 0.3. If A and B are mutually exclusive events, then find the probability that neither A nor B happen.

6. Two dice are rolled once. Find the probability of getting an even number on the first die or total of face sum 8.

7. From a well shuffled pack of 52 cards, a card is drawn at random. Find the probability of it being either a red king or a black queen.

8. A box contains cards numbered 3, 5, 7, 9, …, 35, 37. A card is drawn at random from the box. Find the probability that the drawn card have either multiples of 7 or a prime number.

9. Three unbiased coins are tossed once. Find the probability of getting atmost 2 tails or at least 2 heads.

10. The probability that a person will get an electrification contract is $\frac{3}{5}$ and the probability that he will not get plumbing contract is $\frac{5}{8}$. The probability of getting at least one contract is $\frac{5}{7}$. What is the probability that he will get both?

11. In a town of 8000 people, 1300 are over 50 years and 3000 are female. It is known that 30% of the female are over 50 years. What is the probability that a chosen individual from the town is either a female or over 50 years?

12. A coin is tossed thrice. Find the probability of getting exactly two heads or atleast one tail or consecutive two heads.

13. If A, B, C are any three events such that probability of B is twice as that of probability of A and probability of C is thrice as that of probability of A and if $P(A\cap B) = \frac{1}{6}$, $P(B\cap C) = \frac{1}{4}$, $P(A\cap C) = \frac{1}{8}$, $P(A\cup B\cup C) = \frac{9}{10}$, $P(A\cap B\cap C) = \frac{1}{15}$, then find P(A), P(B) and P(C)?

14. In a class of 35, students are numbered from 1 to 35. The ratio of boys to girls is 4:3. The roll numbers of students begin with boys and end with girls. Find the probability that a student selected is either a boy with prime roll number or a girl with composite roll number or an even roll number.

UNIT EXERCISE – 8

1. The mean of the following frequency distribution is 62.8 and the sum of all frequencies is 50. Compute the missing frequencies f_1 and f_2.

Class Interval	0-20	20-40	40-60	60-80	80-100	100-120
Frequency	5	f_1	10	f_2	7	8

2. The diameter of circles (in mm) drawn in a design are given. Calculate the standard deviation.

Diameters	33-36	37-40	41-44	45-48	49-52
Number of circles	15	17	21	22	25

3. The frequency distribution is given. In the table, k is a positive integer, has a variance of 160. Determine the value of k.

x	k	$2k$	$3k$	$4k$	$5k$	$6k$
f	2	1	1	1	1	1

4. The standard deviation of some temperature data in degree Celsius (°C) is 5. If the data were converted into degree Fahrenheit (°F) then what is the variance?

5. If for a distribution, $\Sigma(x-5) = 3$, $\Sigma(x-5)^2 = 43$, and total number of observations is 18, find the mean and standard deviation.

Subscribe more Us YouTube/ MKS TAMIL FRIENDS

6. Prices of peanut packets in various places of two cities are given below. In which city, prices were more stable?

Prices in city A	20	**22**	**19**	**23**	**16**
Prices in city B	**10**	**20**	**18**	**12**	**15**

7. If the range and coefficient of range of the data are 20 and 0.2 respectively, then find the largest and smallest values of the data.

8. If two dice are rolled, then find the probability of getting the product of face value 6 or the difference of face value 5.

9. In a two children family, find the probability that there is at least one girl in a family.

10. A bag contains 5 white and some black balls. If the probability of drawing a black ball from the bag is twice the probability of drawing a white ball then find the number of black balls.

11. The probability that a student will pass the final examination in both English and Tamil is 0.5 and the probability f passing neither is 0.1. If the probability of passing the English examination is 0.75. What is the probability of passing the Tamil examination?

12. The king, Queen and jack of the suit spade are removed from a deck of 52 cards. One card is selected from the remaining cards. Find the probability of getting (i) a diamond (ii) a queen (iii) a spade (iv) a heart card bearing the number 5.

****

8 MARKS

UNIT -3 - ALGEBRA

Ex 3.48 Discuss the nature of solutions of the following quadratic equations .

(i) $x^2+x-12=0$ (ii) $x^2-8x+16=0$ (iii) $x^2+2x+5=0$

Ex 3.49 Draw the graph of $y = 2x^2$ and hence solve $2x^2 - x - 6=0$.

Ex 3.50 Draw the graph of $y=x^2+4x+3$ and hence find the roots of $x^2+x+1=0$.

Ex 3.51 Draw the graph of $y=x^2+x-2$ and hence solve $x^2+x-2=0$.

Ex 3.52 Draw the graph of $y=x^2-4x+3$ and use it to solve $x^2-6x+9=0$.

EXERCISE 3.15

1. Graph the following quadratic equations and state their nature of solutions.

(i) $x^2-9x+20=0$ (ii) $x^2-4x+4=0$ (iii) $x^2+x+7=0$ (iv) $x^2-9=0$

(v) $x^2-6x+9=0$ (vi) $(2x-3)(x+2)=0$

2. Draw the graph of $y = x^2-4$ and hence solve $x^2-x-12=0$

3. Draw the graph of $y = x^2+x$ and hence solve $x^2+1=0$.

4. Draw the graph of $y = x^2+3x+2$ and use it to solve $x^2+2x+1=0$.

5. Draw the graph of $y = x^2+3x-4$ and hence use it to solve $x^2+3x-4=0$.

6. Draw the graph of $y = x^2-5x-6$ and hence solve $x^2-5x-14=0$.

7. Draw the graph of $y = 2x^2-3x-5$ and hence solve $2x^2-4x-6=0$.

8. Draw the graph of $y = (x-1)(x+3)$ and hence solve $x^2-x-6=0$.

UNIT – 4

GEOMETRY

Ex 4.10 Construct a triangle similar to a given triangle PQR with its sides equal to $\frac{3}{5}$ of the corresponding sides of the triangle PQR (scale factor $\frac{3}{5} < 1$).

Ex 4.11 Construct a triangle similar to a given triangle PQR with its sides equal to $\frac{7}{4}$ of the corresponding sides of the triangle PQR (scale factor $\frac{7}{4} > 1$).

MKS TAMIL FRIENDS

Subscribe more Us YouTube/ MKS TAMIL FRIENDS

EXERCISE 4.1

10. Construct a triangle similar to a given triangle PQR with its sides equal to $\frac{2}{3}$ of the corresponding sides of the triangle PQR. (Scale factor $\frac{2}{3}<1$).

11. Construct a triangle similar to a given triangle LMN with its sides equal to $\frac{4}{5}$ of the corresponding sides of the triangle LMN. (Scale factor $\frac{4}{5}<1$).

12. Construct a triangle similar to a given triangle ABC with its sides equal to $\frac{6}{5}$ of the corresponding sides of the triangle ABC. (Scale factor $\frac{6}{5}>1$).

13. Construct a triangle similar to a given triangle PQR with its sides equal to $\frac{7}{3}$ of the corresponding sides of the triangle PQR. (Scale factor $\frac{7}{3}>1$).

Ex 4.17 Construct a ΔPQR in which PQ=8cm, ∠R=60°and the median RG from R to PQ is 5.8cm. Find the length of the altitude from R to PQ.

Ex 4.18 Construct a triangle ΔPQR such that QR=5cm, ∠P=30° and the altitude from P to QR is of length 4.2 cm.

Ex 4.19 Draw a triangle ABC of base BC=8cm, ∠A=60° and the bisector of ∠A meets BC at D such that BD=6cm.

EXERCISE 4.2

12. Construct a ΔPQR which the base PQ=4.5cm, ∟R=35° and the median from R to RG is 6cm.

13. Construct a ΔPQR in which QR=5cm, ∟P=40° and the median PG from P to QR is 4.4cm. Find the length of the altitude from P to QR.

14. Construct a ΔPQR such that QR=6.5cm, ∟P=60° and the altitude from P to QR is of length 4.5cm.

15. Construct a ΔABC such that AB=5.5cm, ∟C=25° and the altitude from C to AB is 4cm.

16. Draw a triangle ABC of base BC=5.6cm, ∟A=40° and the bisector of ∟A meets BC at D such that CD=4cm.

17. Draw ΔPQR such that PQ=6.8cm, vertical angle is 50° and the bisector of the vertical angle meets the base at D where PD=5.2cm.

Ex 4.29 Draw a circle of radius 3cm. Take a point P on this circle and draw a tangent at P.

Ex 4.30 Draw a circle of radius 4cm. At a point L on it draw a tangent to the circle using the alternative segment.

Ex 4.31 Draw a circle of diameter 6cm from a point P, which is 8cm away from its centre. Draw the two tangents PA and PB to the circle and measure their lengths.

EXERCISE 4.4

12. Draw a tangent at any point R on the circle of radius 3.4cm and centre at P?

13. Draw a circle of radius 4.5cm. Take a point on the circle. Draw the tangent at that point using the alternative segment theorem.

14. Draw the two tangents form a point which is 10cm away from the centre of a circle of radius 5cm. Also, measure the lengths of the tangents.

15. Take a point which is 11cm away from the centre of a circle of radius 4cm and draw the two tangents to the circle from that point.

16. Draw the two tangents from a point which is 5cm away from the centre of a circle of diameter 6cm. Also, measure the lengths of the tangents.

17. Draw a tangent to the circle from the point P having radius 3.6cm, and centre at O. Point P is at a distance 7.2cm from the centre.

MKS TAMIL FRIENDS

Subscribe more Us YouTube/ MKS TAMIL FRIENDS